Chapter 10
Mechanical Properties of Fluids

1 Marks Questions

1.State the law of floatation?

Ans.Law of floatation states that a body will float in a liquid, if weight of the liquid displaced by the immersed part of the body is at least equal to or greater than the weight of the body.

2. The blood pressure of humans is greater at the feet than at the brain?

Ans.The height of the blood column in the human body is more at the feet than at the brain as since pressure is directly dependent on height of the column, so pressure is more at feet than at the brain.

3. Define surface tension?

Ans.It is measured as the force acting on a unit length of a line imagined to be drawn tangentially anywhere on the free surface of the liquid at rest.

4.Does Archimedes principle hold in a vessel in a free fall?

Ans. Archimedes's Principle will not hold in a vessel in free – fall as in this case, acceleration due to gravity is zero and hence buoyant force will not exist.

5.Oil is sprinkled on sea waves to calm them. Why?

Ans. Since the surface tension of sea-water without oil is greater than the oily water, therefore the water without oil pulls the oily water against the direction of breeze, and sea waves calm down.

Get More Learning Materials Here : CLICK HERE www.studentbro.in

6.A drop of oil placed on the surface of water spreads out, but a drop of water placed on oil contracts. Why?

Ans . Since the cohesive forces between the oil molecules are less than the adhesive force between the oil molecules and the drop of oil spreads out and reverse holds for drop of water.

7.Water rises in a capillary tube but mercury falls in the same tube. Why?

Ans . The capillary rise is given by :→

$$h = \frac{2T\cos\theta}{rPg}$$

h = height of capillary

T = Surface tension

Θ = Angle of contact

r = Radius of capillary

P = Density of liquid

g = Acceleration due to gravity

For mercury – glass surface, θ is obtuse hence Cos θ is negative, hence h is negative hence mercury will depress below the level of surrounding liquid.

8.The diameter of ball A is half that of ball B. What will be their ratio of their terminal velocities in water?

Ans. The terminal velocity is directly proportional to the square of radius of the ball, therefore the ratio of terminal velocities will be 1:4.

9.Find out the dimensions of co-efficient of viscosity?

Ans. Since

Get More Learning Materials Here : CLICK HERE www.studentbro.in

$$f = \eta A \frac{dv}{dx}$$

f=viscous force

A=Area

$\frac{dv}{dx}$ = velocity gradient

η=co-efficient of viscosity

$$\Rightarrow \eta = \frac{f}{A\frac{dv}{dx}}$$

$$\eta = \frac{N}{[L^2]\left[\frac{1}{T}\right]}$$

$$1N = [MLT^{-2}]$$

$$\eta = \frac{[ML\ T^{-2}]}{[L^2][T^{-1}]}$$

$$\eta = [ML^{-1}\ T^{-1}]$$

10.Define viscosity?

Ans. Viscosity is the property of a fluid by virtue of which an internal frictional force comes into play when the fluid is in motion and opposes the relative motion of its different layers.

11.What is the significance of Reynolds's Number?

Ans. Reynolds's Number (N_R)

$$\frac{SDV_c}{n}$$

Get More Learning Materials Here : CLICK HERE www.studentbro.in

s = Density of liquid

D = Diameter of tube

V_C = Critical velocity

n = Co-efficient of viscosity

If N_R lies b/w o to 2000, the flow of liquid is stream lined if N_R lies above 3000, the flow of liquid is turbulent.

12.Give two areas where Bernoulli's theorem is applied?

Ans. Bernoulli's theorem is applied in atomizer and in lift of an aero plane wing.

13.What is conserved in Bernoulli's theorem?

Ans. According to Bernoulli's theorem, for an incompressible non – Viscous liquid (fluid) undergoing steady flow the total energy of liquid at all points is constant.

14.If the rate of flow of liquid through a horizontal pipe of length l and radius R is Q. What is rate of flow of liquid if length and radius of tube is doubled?

Ans . From Poiseuille's formula, rate of flow of liquid through a tube of radius 'R' is and length 'l' is :-

$$Q=\frac{\pi PR^4}{8\eta l} \rightarrow 1)$$

If R and l are doubled then rate of flow Q_1 is

$$Q_1=\frac{\pi P(2R)^4}{8\eta(2l)}$$

$$Q_1=\frac{16\pi PR^4}{2\ 8\eta l} \quad \text{(Using equation 1))}$$

Get More Learning Materials Here : CLICK HERE www.studentbro.in

$Q_1 = 8\ Q$

15.Water is coming out of a hole made in the wall of tank filled with fresh water. If the size of the hole is increased, will the velocity of efflux change?

Ans. Velocity of efflux, $V = \sqrt{2gh}$, Since the velocity of efflux is independent of area of hole, it will remain the same.

16.The accumulation of snow on an aero plane wing may reduce the lift. Explain?

Ans . Due to the accumulation of snow on the wings of the aero plane, the structure of wings no larger remains as that of aerofoil. As a result, the net upward force (i.e. lift) is decreased.

17.The antiseptics used for cuts and wounds in human flesh have low surface tension. Why?

Ans. Since the surface tension of antiseptics is less, they spread more on cuts and wounds and as a result, cut or wound is healed quickly.

18.Why should detergents have small angles of contact?

Ans. Since, Capillary rise = h = $\frac{2T\cos\theta}{rPg}$

i.e. h is directly dependent on θ (Angle of contact)

Now If θ→ Small then Cos θ is large and if detergents should have smaller angle of contact then detergent will pentrate more in the cloth and clean better.

19. Can Bernoulli's equation be used to describe the flow of water through a rapid in a river? Explain.

Ans. No

Bernoulli's equation cannot be used to describe the flow of water through a rapid in a river

Get More Learning Materials Here : CLICK HERE www.studentbro.in

because of the turbulent flow of water. This principle can only be applied to a streamline flow.

---

20. Does it matter if one uses gauge instead of absolute pressures in applying Bernoulli's equation? Explain.

Ans. No. It does not matter if one uses gauge pressure instead of absolute pressure while applying Bernoulli's equation. The two points where Bernoulli's equation is applied should have significantly different atmospheric pressures.

---

21. Two vessels have the same base area but different shapes. The first vessel takes twice the volume of water that the second vessel requires to fill upto a particular common height. Is the force exerted by the water on the base of the vessel the same in the two cases? If so, why do the vessels filled with water to that same height give different readings on a weighing scale?

Ans. Yes

Two vessels having the same base area have identical force and equal pressure acting on their common base area. Since the shapes of the two vessels are different, the force exerted on the sides of the vessels has non-zero vertical components. When these vertical components are added, the total force on one vessel comes out to be greater than that on the other vessel. Hence, when these vessels are filled with water to the same height, they give different readings on a weighing scale.

Get More Learning Materials Here : CLICK HERE www.studentbro.in

2 Marks Questions

1.Write the characteristics of displacement?

Ans: (1) It is a vector quantity having both magnitude and direction.

(2) Displacement of a given body can be positive, negative or zero.

2.

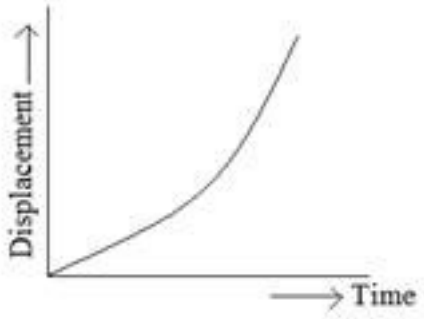

Draw displacement time graph for uniformly accelerated motion. What is its shape?

Ans: The graph is parabolic in shape

3.Sameer went on his bike from Delhi to Gurgaon at a speed of 60km/hr and came back at a speed of 40km/hr. what is his average speed for entire journey.

Ans:

$$\upsilon av = \frac{2\upsilon_1\upsilon_2}{\upsilon_1 + \upsilon_2} = \frac{2 \times 60 \times 40}{60 + 40} = 48 km/hr.$$

4.What causes variation in velocity of a particle?

Ans: Velocity of a particle changes

(1) If magnitude of velocity changes

(2) If direction of motion changes.

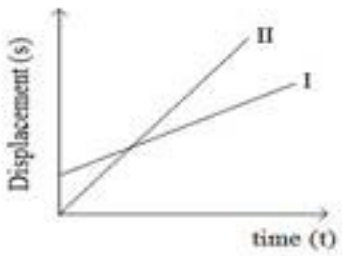

Get More Learning Materials Here : CLICK HERE www.studentbro.in

5.Figure. Shows displacement – time curves I and II. What conclusions do you draw from these graphs?

Ans:

(1) Both the curves are representing uniform linear motion.

(2) Uniform velocity of II is more than the velocity of I because slope of curve (II) is greater.

6.Displacement of a particle is given by the expression x = $3t^2$ + 7t – 9, where x is in meter and t is in seconds. What is acceleration?

Ans: $x = 3t^2 + 7t - 9$

$$\upsilon = \frac{dx}{dt} = 6t + 7 \text{ m/s}$$

$$a = \frac{d\vartheta}{dt} = 6m/s^2$$

7.A particle is thrown upwards. It attains a height (h) after 5 seconds and again after 9s comes back. What is the speed of the particle at a height h?

Ans: $s = ut + \frac{1}{2}at^2$

As the particle comes to the same point as 9s where it was at 5s. The net displacement at 4s is zero.

$$0 = \upsilon \times 4 - \frac{1}{2}(g) \times (4)^2$$

$$4\upsilon = \frac{1}{2} \times 9.8 \times 16$$

$$\upsilon = 2 \times 9.8$$

$$\upsilon = 19.6m/s$$

Get More Learning Materials Here : CLICK HERE www.studentbro.in

8.

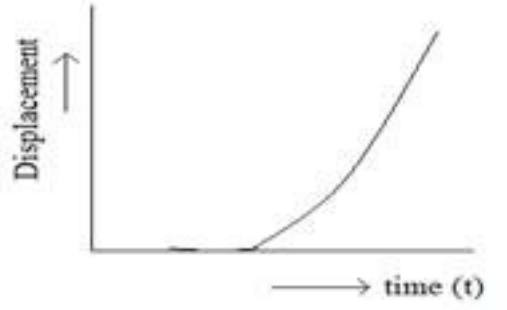

Draw displacement time graph for a uniformly accelerated motion? What is its shape?

Ans: Graph is parabolic in shape

9.The displacement x of a particle moving in one dimension under the action of constant force is related to the time by the equation where x is in meters and t is in seconds. Find the velocity of the particle at (1) t = 3s (2) t = 6s.

Ans: $t = \sqrt{x} - 3$

$\sqrt{x} = t + 3$

$x = (t+3)^2$

(i) $\upsilon = \frac{dx}{dt} = 2(t+3)$

For $t = 3$ sec $\upsilon = 2(3+3) = 12 m/s$

(ii) For $t = 6$ sec $\upsilon = 2(6+3) = 18 m/s$

10.A balloon is ascending at the rate of 4.9m/s. A pocket is dropped from the balloon when situated at a height of 245m. How long does it take the packet to reach the ground? What is its final velocity?

Get More Learning Materials Here : CLICK HERE www.studentbro.in

Ans: $u = 4.9m/s\ (upward)$

$h = 245m$

For packet (care of free fall) a = g = 9.8m/s^2 (downwards)

$$s = ut + \frac{1}{2}at^2$$

$$245 = -4.9 \times t + \frac{1}{2}(9.8) \times t^2$$

$$4.9t^2 - 4.9t = 245$$

$t = 7.6s\ or - 5.6s$ Since time cannot be negative

$\therefore$ t = 7.6s

Now $v = u + at$

$v = 69.6m/s$

$$v = -4.9 + (9.8)(76)$$

11.A car moving on a straight highway with speed of 126km/hr. is brought to stop within a distance of 200m. What is the retardation of the car (assumed uniform) and how long does it take for the car to stop?

Ans: $u = 126km/hr = 35m/s$

$v = 0\ s = 200m$

Get More Learning Materials Here : CLICK HERE www.studentbro.in

$$v^2 - v^2 = 29s$$

$$a = \frac{v^2 - v^2}{2s}$$

$$a = \frac{(0)^2 - (126)^2}{2 \times 200} = \frac{(0)^2 - (35)^2}{2 \times 200}$$

a = -3.06m/s^2 (Retardation)

Now V = u + at

$$t = \frac{V - v}{a} = \frac{0 - 35}{-3.06}$$

t = 11.4s

12.State the angle of contact and on what values do the angle of contact depends?

Ans. Angle of contact between a liquid and a solid is defined as the angle enclosed between the tangents to the liquid surface and the solid surface inside the liquid, both the tangents being drawn at the point of contact of liquid with the solid. It depends upon:-

1) Upon nature of liquid and solid in contact

2) The Medium which exists above the free surface of liquid.

13.Hydrostatic pressure is a scalar quantity even though pressure is force divided by area, and force is a vector. Explain?

Ans. Since due to applied force on liquid, the pressure is transmitted equally in all directions, inside the liquid. Since there is no fixed direction for the pressure due to liquid. Hence it is a scalar quantity.

14.Find the work done in blowing a soap bubble of surface tension 0.06 N/m from 2cm radius to 5cm radius?

Get More Learning Materials Here : CLICK HERE www.studentbro.in

Ans. Here, Surface tension = s = 0.06N/m

r_i = 2cm = 0.02m

r_2 = 5cm = 0.05m

Since bubble has two surface, initial surface area of the bubble = $2x4\pi\ r_1^2$

= $2x4\pi(0.02)^2$

= $32\pi x10^{-4}m^2$

Find surface of the bubble = $2x4\pi r_2^2$

= $2x4\pi(0.05)^2$

= $200\pi x10^{-4}m^2$

Increase in surface area = $200\pi x10^{-4}$-$32\pi x10^{-4}$

= $168\pi x10^{-4}m^2$

∴ work done = surface tension x Increase in surface area

= $0.06x168\pi x10^{-4}$

Work done = 0.003168J

15.Why does not the pressure of atmosphere break windows?

Ans. Pressure of atmosphere does not break windows as atmospheric Pressure is exerted on both sides of a window, so no net force is exerted on the window and hence uniform pressure does not break the window.

16.If a big drop of radius R is formed by 1000 small droplets of water, then find the radius of small drop?

Get More Learning Materials Here : CLICK HERE www.studentbro.in

Ans. Let r = Radius of small drop

R = Radius of Big drop

Now, Let P = Density of water

Mass of 1000 small droplets = 1000 × volume × Density = $1000 \times \frac{4}{3}\pi r^3 \times P$

Mass of Big drop = $\frac{4}{3}\pi R^3 \times P$

$\because$ Volume of sphere = $\frac{4}{3} \times \pi \times (\text{radius})^3$

Now, Mass of 1000 small droplets = Mass of Big drop

$$1000 \times \frac{\cancel{4}}{\cancel{3}}\cancel{\pi} r^3 \times \cancel{P} = \frac{\cancel{4}}{\cancel{3}}\cancel{\pi} R^3 \times \cancel{P}$$

$$1000 r^3 = R^3$$

$$r^3 = \frac{R^3}{1000}$$

Taking cube root on both sides:→

$$r = \frac{R}{10}$$

Hence the radius of small drop is $\left(\frac{1}{10}\right)$ times the radius of big drop.

17.A boulder is thrown into a deep lake. As it sinks deeper and deeper into water, does the buoyant force changes?

Ans. The buoyant force does not change as the boulder sinks because the boulder displaces the same volume of water at any depth and because water is practically incompressible, its

Get More Learning Materials Here : CLICK HERE www.studentbro.in

density is practically the same at all depth and hence the weight of water displaced or the buoyant force is same at all depths.

18.At what depth in an ocean will a tube of air have one – fourth volume it will have on reaching the surface? Given Atmospheric Pressure = 76 cm of Hg and density of Hg = 13.6g/cc?

Ans. Let volume of bubble on reaching the surface = V

Let h = height at which volume becomes $\frac{V}{4}$

Now, Initial volume = V_1= V

Final volume = V_2 = $\frac{V}{4}$

Pressure on the bubble at the surface; P_1 = 76cm of Hg

Pressure on the bubble at a depth of h cm is :→

$$P_2 = \left(76 + \frac{h}{13.6}\right) cm \text{ of Hg}$$

Acc, to Boyle's Law,

$$P_1V_1 = P_2V_2$$

$$76 X \cancel{V} = \left(76 + \frac{h}{13.6}\right) X \frac{\cancel{V}}{4}$$

$$76 X 4 = 76 + \frac{h}{13.6}$$

$$304 = 76 + \frac{h}{13.6}$$

Get More Learning Materials Here : CLICK HERE www.studentbro.in

$$304 - 76 = \frac{h}{13.6}$$

$$228 X 13.6 = h$$

h = 3100.8 cm

19.Why is it painful to walk barefooted on a road covered with pebbles having sharp edges?

Ans. It is painful to walk bare – footed on a road covered with pebbles having sharp edges because they have small area and since: Pressure = $\frac{\text{force}}{\text{Arer}}$, Area is less i.e. pressure is more. It Means out feet exert greater pressure on pebbles and in turn pebbles exert equal reaction on the feet.

20.

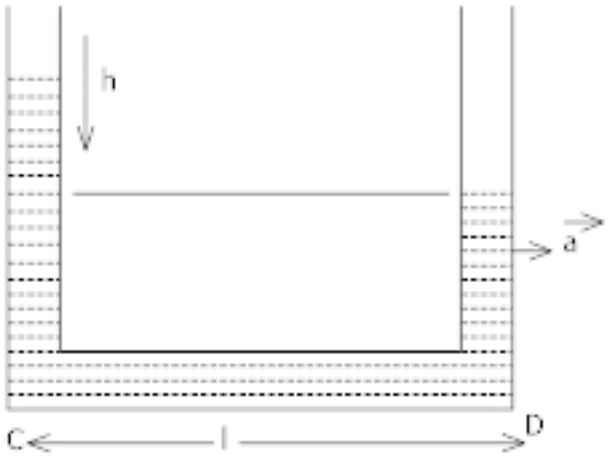

A liquid stands at the same level in the U – lube when at rest. If A is the area of cross section of tube and g is the acceleration due to gravity, what will be the difference in height of the liquid in the two limbs when the system is given acceleration 'a'?

Ans. Let l = Length of the horizontal portion of tube.

Mass of liquid in the portion CD = Volume X Density

Let P = Density of water

Volume = Area X Length

Get More Learning Materials Here : CLICK HERE www.studentbro.in

A = Area of cross – section of tube.

= $a \times l$

So, Mass of liquid in portion CD = $(Al) \times P = AlP$

Force on the above Mass towards left = $M \times \vec{a}$

$\vec{a}$ = acceleration

Force = $AlP \times \vec{a} \rightarrow$ i)

Also due to difference in height of liquid, the downward force exerted on liquid in the horizontal portion CD $\Rightarrow$

Pressure = $\frac{\text{force}}{\text{Area}}$

Pressure = h P g

h = height; P = Density; g = acceleration due to gravity

So, Force = Pressure X Area

Force = h P g X A →2)

Equating equation 1) and equation 2) for force on C D :→

$$\cancel{A}l\cancel{P} \times a = h\cancel{P}g \times \cancel{A}$$

$$h = \frac{al}{g}$$

21.Two ballons that have same weight and volume contains equal amounts of helium. One is rigid and other is free to expand as outside pressure decreases. When released, which balloon will rise higher?

Ans. The balloon that is free to expand will displace more air as it rises than the balloon is rigid and restrained from expanding. Since the balloon is free to expand will experience

Get More Learning Materials Here : CLICK HERE www.studentbro.in

more buoyant force and rises higher.

22.An object floats on water with 20% of its volume above the water time. What is the density of object? Given Density of water = 1000kg|m^3.

Ans. Let volume of entire object = V

Volume of object under water $V_W = V - \frac{20}{100} \times V$

$$V_W = V - \frac{20V}{100}$$

$$Vw = \frac{100V - 20V}{100}$$

$$Vw = \frac{80V}{100}$$

$$Vw = 0.8V$$

Let Pw = Density of water

Buoyant force, $F_B = V_W \times P_W \times g$

g = acceleration due to gravity

$F_B = 0.8\ V \times P_W\ g \rightarrow 1)$

If P = Density of object

Weight of object = Mass × Acceleration due to gravity

Mass of object = Volume of object × Density

= V × P

Weight of object = P V g $\rightarrow$ 2)

Get More Learning Materials Here : CLICK HERE www.studentbro.in

Acc. to principle of floatation,

Buoyant force = Weight of object

From equation 1) & 2)

$$0.8\cancel{V} \times P_W \cancel{g} = P\cancel{V}\cancel{g}$$

$$P = P_W \times 0.8$$

Now, Density of water = P_W=1000

P = 1000 X 0.8

P = 800Kg|m^3

Hence, Density of object = 800 Kg|m^3.

23.A cubical block of iron 5cm on each side is floating on mercury in a vessel:-

1) What is the height of the block above mercury level?

2) Water is poured into vessel so that it just covers the iron block. What is the height of the water column?

Given Density of mercury = 13.6g|cm^3 and Density of iron = 7.2g|cm^3

Ans. 1) Let h = height of cubical block above mercury level

Volume of cubical Iron Block = l × b × h

= 5 × 5 × 5

= 125 cm^3.

Mass of cubical Iron Block = Volume × Density of Iron

= 125 × 7.2

Get More Learning Materials Here : CLICK HERE www.studentbro.in

= 900 g → 1)

Volume of Mercury displaced = Length × Breadth × Decreased height

= l × b × (5 – h)

= 5 × 5 × (5 – h)

Mass of Mercury displaced = Volume of Mercury × Density of Mercury

= 5 × 5 × (5 – h) × 13.6 → 2)

From, Principle of flotation :→

Weight of Iron Block = Weight of Mercury Displaced

Mass of Iron Block × $\vec{g}$ = Mass of Mercury Displaced × $\vec{g}$

From equation 1) & 2)

$$900\times\vec{g}=5\times5\times(5\text{-h})\times13.6\times\vec{g}$$

$$900=5\times5(5\text{-h})\times13.6$$

$$900=125\times13.6\times(5\text{-h})$$

$$900=1700\times(5\text{-h})$$

$$\frac{900}{1700}=5-h$$

h = 2.35cm

$$5-h=2.65$$

$$h=5-2.65$$

2) When water is poured, let x = height of block in water

∴ Depth of block in mercury = (5 – x) cm

Get More Learning Materials Here : CLICK HERE www.studentbro.in

Mass of water displaced = 5 × 5 × x × 1 = 25 x gm

1 = Density of water in g|cm^3

Mass of Mercury displaced = 5 × 5 × (5 – x) × 13.6 = 25 X 13.6 (5 – x) gm

Acc. to principle of floatation,

Weight of Iron Block = Weight of water displaced + Weight of mercury displaced.

900 = 25 x + (25 × 13.6 (5-x))

900 = 25 x + 1700 (5-x)

900 = 25 x + 8500 – 1700 x

900 – 8500 = - 1700 x + 25 x

$$\cancel{-}7600 = \cancel{-}1450x$$

$$\frac{7600}{1450} = x$$

2.54 cm = x

24.What should be the pressure inside a small air bubble of 0.1mm radius situated just below the water surface? Surface tension of water = 7.2 × 10^{-2} N/m and atmospheric pressure = 1.013 × 10^5 N/m^2?

Ans. Radius of air bubble ; R = 0.1mm

= 0.1 × 10^{-3} m (1 mm=10^{-3}m)

Surface tension of water, T = 7.2 × 10^{-2} N|m.

The excess pressure inside an air bubble is given by :→

$$P_2 - P_1 = \frac{2T}{R}$$

Get More Learning Materials Here : CLICK HERE www.studentbro.in

P_2 = Pressure inside air bubble

P_1 = Atmospheric pressure

$$P_2 - P_1 = \frac{2\times(7.2\times10^{-2})}{0.1\times10^{-3}} = 1.44\times10^3 N/m^2.$$

$$Now,\ P_2 = P_1 + 1.44\times10^3 N/m^2$$

$$= 1.013\times10^5 + 1.44\times10^3$$

$$= 1.027\times10^5 N/m^2$$

25.Why is a soap solution a better cleansing agent than ordinary water?

Ans. Since a cloth has narrow spaces in the form of fine capillaries, Capillary rise is given by:→

h = height of capillary

T = Tension surface

Θ = Angle of contact

r = Radius

P = Density

g = Acceleration due to gravity.

$$h = \frac{2TCos\theta}{rPg}$$

Now, addition of soap to water reduces the angle of contact θ, this will increase Cosθ and hence the value of h. that is, the soap water will rise more in narrow spaces in the cloth and clean fabrics better than water alone.

26.If the radius of a soap bubble is r and surface tension of the soap solution is T.

Get More Learning Materials Here : CLICK HERE www.studentbro.in

Keeping the temperature constant, what is the extra energy needed to double the radius of soap bubble?

Ans. Initial radius = r

Surface Tension = T

Surface Area = $4\pi r^2$

Energy required to blow a soap babble of radius r (E_1) =

Surface Tension × 2 × Surface Area

(∵ 2 because bubble has two surfaces)

$E_1 = T \times 2 \times (4 \pi r^2)$

$E_1 = 8 \pi r^2 T \rightarrow 1)$

Final Radius = 2r

Surface Tension = T

Surface Area = $4 \pi (2r)^2$

$= 16 \pi r^2$

Energy required to blow a soap bubble of Radius 2 r (E_2)

= surface Tension × 2 × Surface Area

$E_2 = T \times 2 \times (416 \pi r^2)$

$= 32 \pi r^2 T \rightarrow 2)$

Extra energy required : → $E_2 - E_1$

$= 32 \pi r^2 T - 8 \pi r^2 T$

Get More Learning Materials Here : CLICK HERE www.studentbro.in

$= 24 \pi r^2 T$

27.Find the work done in breaking a water drop of radius 1 mm into 1000 drops. Given the surface tension of water is 72×10^{-3} N/m?

Ans. Initial Radius = R = 10^{-3} m (= 1 mm)

Final Radius = r

Since 1 drop breaks into 1000 small droplets, so

Initial volume = 1000 X Final Volume

$$\frac{\cancel{4}}{\cancel{3}}\cancel{\pi}R^3 = 1000 \times \frac{\cancel{4}}{\cancel{3}}\cancel{\pi}r^3$$

$$R^3 = 10^3 r^3$$

$$r^3 = \frac{R^3}{10^3}$$

On, taking cube root on both sides, $r = \frac{R}{10} \rightarrow 1)$

Initial Surface Area = $4 \pi R^2$

$$= 4 \times \frac{22}{7} \times \left(10^{-3}\right)^2$$

$$= 4 \times \frac{22}{7} \times 10^{-6} m^2 \rightarrow 2)$$

Final Surface Area = $1000 \times (4 \pi r^2)$

$$= 1000 \times 4 \times \frac{22}{7} \times \left(\frac{10^{-3}}{10}\right)^2 \left(r = \frac{R}{10}\right) form\ eq^4\ 1)$$

Get More Learning Materials Here : CLICK HERE www.studentbro.in

$$=4X\frac{22}{7}\times10^{-8}\times10^{3}$$

$$=4\times\frac{22}{7}\times10^{-5}-3)$$

Increase in Surface Area = Final surface Area – Initial surface Area

$$=4X\frac{22}{7}\times10^{-5}-4\times\frac{22}{7}\times10^{-6}(\rightarrow4)$$

Now, work Done = Surface Tension X Increase in surface Area

$$=72X10^{-3}\times\left(4\times\frac{22}{7}\times10^{-5}-4\times\frac{22}{7}\times10^{-6}\right)(from\ eq^{4}\ 4))$$

$$=72\times4\times\frac{22}{7}\times10^{-3}\left(10^{-5}-10^{-6}\right)$$

$$=72\times4\times\frac{22}{7}\times10^{-3}\times10^{-5}\left(1-10^{-1}\right)$$

Work Done $=72\times4\times\frac{22}{7}\times10^{-8}\left(1-\frac{1}{10}\right)$

$$=72\times4\times\frac{22}{7}\times10^{-8}\times\frac{9}{10}$$

Work Done = 8.14×10^{-6}J

28.What is the energy stored in a soap babble of diameter 4 cm, given the surface tension = 0.07 N/m?

Ans. Diameter of soap bubble = 4 cm = 4×10^{-2}m

Radius of soap bubble = 2×10^{-2}m

Increase in surface Area = $2\times4\pi R^{2}$

Get More Learning Materials Here : CLICK HERE www.studentbro.in

(∵ 2, a bubble has 2 surfaces)

Increase in Surface Area = 2 × 4 π × (2 X 10^{-2})^2

$$= 2\times 4\pi\times 4\times 10^{-4}$$

$$= 8\times 4\pi\times 10^{-4} m^2$$

Now, energy stored = Surface Tension × Increase in Surface Area

$$= T\times 8\times 4\pi\times 10^{-4}$$

$$= 0.07\times 8\times 4\times \frac{22}{7}\times 10^{-4}$$

Energy Stored $= 0.07\times 2\times 4\times \frac{22}{7}\times 4\times 10^{-4}$

$$= \frac{7\times 8\times 22\times 4}{7} X10^{-4}\times 10^{-2}$$

$$= 7\times 10^{-4} J$$

29.What is the work done in splitting a drop of water of 1 mm radius into 64 droplets? Given the surface tension of water is 72 × 10^{-3} N/m^2?

Ans. Let R = radius of bigger drop = 1mm = 10^{-3}m

r = radius of smaller drop

Bigger volume = 64 × smaller Volume

$$\frac{4}{3}\pi R^3 = 64\times \frac{4}{3}\pi r^3$$

$$R^3 = 64r^3$$

Get More Learning Materials Here : CLICK HERE www.studentbro.in

$$r^3 = \frac{R^3}{64}$$

Taking cube root on both sides

$$r = \frac{R}{4} = \frac{10^{-3}}{4} \quad \rightarrow 1)$$

Initial Surface Area = 4 π R^2

$$= 4 \times \pi \times \left(10^{-3}\right)^2 \quad \rightarrow 2)$$

Final Surface Area = $4\pi r^2 \times 64$

$$= 4\pi \times \left(\frac{R}{4}\right)^2 \times 64$$

$$= 4 \times \pi \times \frac{\left(10^{-3}\right)^2}{16} \times 64 \quad \rightarrow 3)$$

Increase in Surface = Final Surface Area – Initial Surface Area

$$= 64 \times 4\pi \times \left(\frac{10^{-3}}{4}\right)^2 - 4\pi \times \left(10^{-3}\right)^2$$

$$(\because \textit{from} \text{ equation } 2 \,\&3 \rightarrow)$$

Work Done = Surface Tension ×Increase in Surface Area

$$= 72 \times 10^{-3} \times \left(64 \times 4\pi \times \frac{10^{-6}}{4} - 4\pi \times 10^{-6}\right)$$

$$(\because \textit{from} \text{ equation } \rightarrow 4)$$

$$= 72 \times 4\pi \times 10^{-3} \times 10^{-6} \left(\frac{64}{4} - 4\right)$$

Get More Learning Materials Here : CLICK HERE www.studentbro.in

$$= 72 \times 4 \times \frac{22}{7} \times 10^{-9} \times (16-4)$$

$$= \frac{72 \times 4 \times 22 \times 12 \times 10^{-9}}{7}$$ Work Done = 2.7×10^{-6} J

30.What is terminal velocity? What is the terminal velocity of a body in a freely falling system?

Ans. It is the maximum constant velocity acquired by the body while falling freely in a viscous medium. In a freely falling system, g = 0. Therefore, the terminal velocity of the body will also be zero.

31.What is the cause of viscosity in a fluid? How does the flow of fluid depend on viscosity?

Ans. Internal friction is the cause of viscosity of fluid. The flow of fluid decreases when viscosity increases, because viscosity is a frictional force and greater the friction, lesser is the flow of liquid.

32.If eight rain drops each of radius 1 mm are falling through air at a terminal velocity of 5 cm | s. If they coalesce to form a bigger drop, what is the terminal velocity of bigger drop?

Ans. Let the radius of smaller drop = r

Let the radius of bigger drop = R

Volume of smaller drop = $\frac{4}{3}\pi r^3$

Volume of bigger drop = $\frac{4}{3}\pi R^3$

Now, according to the question,

Get More Learning Materials Here : CLICK HERE www.studentbro.in

Volume of bigger drop = Volume of 8 smaller drops.

$$\frac{\cancel{4}}{\cancel{3}}\cancel{\pi}R^3 = 8\times\frac{\cancel{4}}{\cancel{3}}\cancel{\pi}r^3$$

$$R^3 = 8r^3$$

Taking cube – root

$$R = 2r$$

$$=2\text{X}1\text{ mm}$$

$$(r = 1mm\ (\text{Given}))$$

$$=2\text{ mm}$$

$$=0.2\text{cm}(1cm = 10mm)$$

Now, Terminal velocity of each small drop = $N_T = \frac{2}{9}\times\frac{r^2}{\eta}(P\text{-}\sigma)g \rightarrow 1)$

Terminal velocity of bigger drop = $V_T = \frac{2}{9}\times\frac{R^2}{\eta}(P-\sigma)g \rightarrow 2)$

η = Co-efficient of viscosity

P = Density of body

σ = Density of fluid

g = acceleration due to gravity

Dividing eq^4 2) by 1)

$$\frac{V_T}{N_T} = \frac{R^2}{r^2}$$

$$V_T = N_T\times\frac{R^2}{r^2}$$

Get More Learning Materials Here : CLICK HERE www.studentbro.in

Given Terminal velocity of small drop = 5 cm | s

$$V_T = 5 \times \frac{(0.2)^2}{(0.1)^2}$$

$$= 5 \times \frac{0.04}{0.01}$$

V_T = 20 cm |s

33.Why does the cloud seem floating in the sky?

Ans. The terminal velocity of a raindrop is directly proportional to the square of radius of drop. When falling, large drops have high terminal velocities while small drops have small terminal velocities hence the small drops falls so slowly that cloud seems floating.

34.A metal plate 5 cm × 5 cm rests on a layer of castor oil 1 mm thick whose co-efficient of viscosity is 1.55 Nsm^{-2}. What is the horizontal force required to more the plate with a speed of 2 cm | s?

Ans. Length of metal plate = 5 cm

Breadth of metal plate = 5 cm

A = Area of metal plate = Length X Breadth

A = 5 × 5

A = 25 cm^2

Co – efficient of viscosity = $\eta = 1.55 Ns \mid m^2$

d x = Small thickness of layer = 1 mm = 10^{-3}m

Small velocity = d v = 2 × 10^{-2} m | s

Now, velocity gradient =

Get More Learning Materials Here : CLICK HERE www.studentbro.in

$$\frac{dv}{dx} = \frac{2\times10^{-2}}{10^{-3}} = 2\times10^{-2+3}$$

$$=2\times10^{1}$$

$$=20 \text{ m.}$$

Now, horizontal force F= $\eta A \frac{dv}{dx}$

$$F = 1.55\times25\times10^{-4}\times\frac{2\times10^{-2}}{10^{-3}}$$

$$=1.55\times25\times10^{-4}\times20$$

F = 0.0775 N

35.A small ball of mass 'm' and density 'd' dropped in a viscous liquid of density 'd'. After some time, the ball falls with a constant velocity. What is the viscous force on the ball?

Ans. Now, Volume = $\frac{\text{Mass}}{\text{Density}}$

Mass of ball = m

Density of ball = d

Volume of ball = $V=\frac{m}{d}$

Density of viscous liquid = d_1

Mass of liquid displaced by the ball = $m_1 = \frac{m}{d}\times d_1 \rightarrow 1)$

When the ball falls with a constant velocity (terminal velocity), we have :→

Get More Learning Materials Here : CLICK HERE www.studentbro.in

Viscous force F = weight of ball in water →2)

Weight of ball in water = Weight of ball – Weight of liquid displaced by the ball

$=mg-m_1g$

$=mg-\frac{mgd_1}{d}$ (Using equation 1))

$=mg\left(1-\frac{d_1}{d}\right)$

Hence from equation 2)

Viscous force, F = $mg\left(1-\frac{d_1}{d}\right)$

36.Water flows faster than honey. Why?

Ans. Since from, Poiseuille's formula,

V = $\frac{\pi Pr^4}{8\eta l}$

V = Volume of liquid plowing per second

R = Radius of narrow tube

P = Pressure difference across 2 ends of tube.

η = co-efficient of viscosity

L = height of tube.

Since, V $\alpha \frac{1}{\eta}$, η for water is less than honey, so V for water is greater and hence it flows faster.

Get More Learning Materials Here : CLICK HERE www.studentbro.in

37.What is stoke's law and what are the factors on which viscous drag depends?

Ans. Acc. to stoke's law:-

F = 6 π η r v $\rightarrow$The viscous drag force F depends on :-

F = Viscous drag

1) η = co-efficient of viscosity

2) r = radius of spherical body

3) V = Velocity of body

38.Water flows through a horizontal pipe of which the cross – section is not constant. The pressure is 1cm of mercury where the velocity is 0.35m/s. Find the pressure at a point where the velocity is 0.65m/s.

Ans. At one point, P, = 1cmof Hg

= 0.01m of Hg

= 0.01 x (13.6×10^3) x 9.8 Pa

Velocity, V_1 = 0.35m|s

At an other point, P_2 = ?

V_2 = 0.65m|s

Density of water, s = 10^3 Kg | m^3

Acc. to Bernoulli's theorem,

$$P_1 + \frac{1}{2} s V_1^2 = P_2 + \frac{1}{2} s V_2^2$$

$$P_2 = P_1 - \frac{1}{2} s \left(V_2^2 - V_1^2\right)$$

Get More Learning Materials Here : CLICK HERE www.studentbro.in

$= 0.01x13.6x10^3x9.8-\frac{1}{2}x10^3\left((0.65)^2-(0.35)^2\right)$

$= 13.6x10^1x9.8-\frac{1}{2}x10^3(o.4225-0.1225)$

$= 1332.8-\frac{1}{2}x10^3x(0.3)$

$= 1332.8-0.15x10^3$

= 1332.8 – 150

= 1182.8 Pa or $\frac{1182.8}{9.8x13.6x10^3}m\ of$ Hg

P_2 = 0.00887 m 0f Hg

39.Two pipes P and Q having diameters 2×10^{-2} m and 4×10^{-2} m respectively are joined in Series with the main supply line of water. What is the velocity of water flowing in pipe P?

Ans. Diameter of pipe P = 2×10^{-2} m

Diameter of Pipe Q = 4×10^{-2} m

Acc. to the equation of continuity;

$a_1v_1 = a_2v_2 \quad a_pv_p = a_Qv_Q \quad \rightarrow A)$

a_Q, a_P = Cross – section area of pipe P and Q

v_P, v_Q = Velocity of liquid at pipe P and Q

Now, $a_Q = \pi r^2$ r=radius

Get More Learning Materials Here : CLICK HERE www.studentbro.in

$$a_Q = \pi\left(\frac{d_Q}{2}\right)^2$$

$$a_Q = \frac{\pi}{4} d_Q^{\ 2} \rightarrow 1)$$

$$a_P = \frac{\pi}{4} d_P^{\ 2} \rightarrow)$$

Now, from equation A)

$$\left(\frac{\pi}{4} d_P^{\ 2}\right) V_P = \left(\frac{\pi}{4} d_Q^{\ 2}\right) V_Q$$

$$d_P^{\ 2}\ V_P = d_Q^{\ 2}\ V_Q$$

$$\frac{V_P}{V_Q} = \left(\frac{d_Q}{d_P}\right)^2$$

$$\frac{V_P}{V_Q} = \left(\frac{4\times10^{-2}}{2\times10^{-2}}\right)^2$$

$$\frac{V_P}{V_Q} = (2)^2$$

$$V_P = 4V_Q$$

i.e. Velocity of water in pipe P is four times the velocity of water in pipe Q.

40.A horizontal pipe of diameter 20 cm has a constriction of diameter 4 cm. The velocity of water in the pipe is 2m/s and pressure is 10 N/m^2. Calculate the velocity and pressure at the constriction?

Ans. Acc. to equation of continuity,

$$a_1 v_1 = a_2 v_2$$

Get More Learning Materials Here : CLICK HERE www.studentbro.in

$$v_2 = \frac{a_1 v_1}{a_2} \rightarrow 1)$$

Now, v_1 = velocity at1 = 2m/s

v_2 = velocity at 2 = ? a_2, a_1 = Cross – Sectional Area at 2 & 1.

$$a_2 = \pi \times r_2^2; \quad r_2 = 2\text{cm}$$

$$a_2 = \pi \times (0.02)^2 m^2 = 2 \times 10^{-2}\text{m}$$

$$a_1 = \pi \times r_1^2$$

$$a_1 = \pi \times (0.1)^2 m^2$$

$$r_1 = 10\text{cm}$$

$$= 10 \times 10^{-2}\text{m}$$

$$= 10^{-1}\text{m}$$

$$= 0.1\text{m}$$

Now, from equation 1)

$$v_2 = \frac{\pi \times (0.1)^2 \times 2}{\pi \times (0.02)^2}$$

$$v_2 = \frac{0.01 \times 2}{2 \times 10^{-4}}$$

$$v_2 = 50 m/s$$

Acc. to Bernoulli's theorem, for the horizontal pipeline, we have,

P_2, P_1 = Pressure at1 & 2

Get More Learning Materials Here : CLICK HERE www.studentbro.in

s = Density

$$P_1 + \frac{1}{2} s v_1^2 = P_2 + \frac{1}{2} s v_2^2$$

$$P_2 = P_1 - \frac{1}{2} s \left(v_2^2 - v_1^2 \right)$$

$$P_1 = 10^7 N / m^2$$

$$v_2 = 50 m / s$$

$$v_1 = 2 m / s$$

$$s = 10^3 Kg / m^3$$

So, $P_2 = 10^7 - \frac{1}{2} \times 10^3 \left[(50)^2 - (2)^2 \right]$

$$= 10^7 - \frac{1}{2} \times 10^3 [2500 - 4]$$

$$= 10^7 - 12.48 \times 10^5$$

$$P_2 = 8.752 \times 10^6 N / m^2$$

41.The reading of a pressure metre attached to a closed is 2.5 × 10^5 N/m^2. On opening the valve of pipe, the reading of the pressure metre reduces to 2.0 × 10^5 N/m^2. Calculate the speed of water flowing through the pipe?

Ans. Pressure $\Rightarrow P_1 = 2.5 \times 10^5 N/m^2$

at end 1

Pressure $\Rightarrow P_2 = 2.0 \times 10^5 N/m^2$

end 2

Get More Learning Materials Here : CLICK HERE www.studentbro.in

$v_1 = 0$ ($\because$ Initially pipe was closed)

$v_2 = ?$

Density of water = s = 1000 Kg | m^3

Acc. to Bernoulli's theorem for a horizontal pipe,

$$P_1 + \frac{1}{2} s v_1^2 = P_2 + \frac{1}{2} s v_2^2$$

$$P_1 = P_2 + \frac{1}{2} s v_2^2$$

$$v_2^2 = \frac{2(P_1 - P_2)}{s}$$

$$v_2^2 = \frac{2(2.5 \times 10^5 - 2 \times 10^5)}{1000}$$

$$v_2^2 = \frac{2 \times 10^5 \times 0.5}{1000}$$

$$v_2 = \sqrt{100}$$

$$v_2 = 10 m/s$$

42.A large bottle is fitted with a siphon made of capillary glass tubing. Compare the Co-efficient of viscosity of water and petrol if the time taken to empty the bottle in the two cases is in the ratio 2:5. Given specific gravity of petrol = 0.8

Ans. $Q_1 = \frac{\pi P_1 R^4}{8 \eta_1 l}$

Q_1 = rate of flow of liquid in case 1

P_1 = Pressure

Get More Learning Materials Here : CLICK HERE www.studentbro.in

R = Radius

s_1 = specific gravity in 1st Case

η_1 = Co-efficient of viscosity

s_2 = Density of water

$$Q_1 = \frac{v}{t_1}$$

v = volume of liquid

t_1 = time Case 1

$$Q_1 = \frac{v}{t_1};\ Q_2 = \frac{\pi P_2^2 R^4}{8\eta_2 l} = \frac{v}{t_2}$$

Now, $\frac{Q_1}{Q_2} = \frac{t_2}{t_1} = \frac{5}{2} \rightarrow 1)$

$$\left(\because \frac{t_2}{t_1} = \frac{5}{2}(given)\right)$$

Now, $\frac{Q_1}{Q_2} = \frac{P_1\eta_2}{P_2\eta_1} \rightarrow ii)$

$$P_1 = s_1 gh$$
$$P_2 = s_2 gh$$

$$\frac{p_1}{P_2} = \frac{s_1}{s_2} = \frac{10^3}{0.8X10^3} = 1.25 \rightarrow 3)$$

Equating equation 1) & 2) for $\frac{Q_1}{Q_2}$

Get More Learning Materials Here : CLICK HERE www.studentbro.in

$$\frac{5}{2}=\frac{P_1\eta_2}{P_2\eta_1}$$

$$\frac{5}{2}=1.25\times\frac{\eta_2}{\eta_1}\ \text{(from equation 3))}$$

$$\frac{\eta_1}{\eta_2}=1.25\times\frac{2}{5}=0.5$$

$$\frac{\eta_1}{\eta_2}=1:2$$

43.Under a pressure head, the rate of flow of liquid through a pipe is Q. If the length of pipe is doubled and diameter of pipe is halved, what is the new rate of flow?

Ans. From Poisudlie's equation for flow liquid through a tube of radius R and length l :→

$$Q=\frac{\pi PR^4}{8\eta l}\rightarrow A)$$

Now if diameter is halved:→

$$D^1=\frac{D}{2}$$

For radius = $2R^1=2\left(\frac{R}{2}\right)$

$$R^1=\frac{R}{2}\rightarrow 1)$$

Length is doubled :→ $l_1=2l\rightarrow 2)$

Rate of flow liquid $\Rightarrow Q^1=\frac{\pi PR^{14}}{8\eta l^1}$

Get More Learning Materials Here : CLICK HERE www.studentbro.in

$$Q^1 = \frac{\pi P\left(\frac{R}{2}\right)^4}{8\eta \times 2l}$$

$$Q^1 = \frac{1}{32}\frac{\pi PR^4}{8\eta l}$$

($\because$ from equation 1)

$$Q^1 = \frac{Q}{32}$$

---

44. A U-shaped wire is dipped in a soap solution, and removed. The thin soap film formed between the wire and the light slider supports a weight of 1.5×10^{-2} N (which includes the small weight of the slider). The length of the slider is 30 cm. What is the surface tension of the film?

Ans. The weight that the soap film supports, W = 1.5×10^{-2} N

Length of the slider, l = 30 cm = 0.3 m

A soap film has two free surfaces.

$\therefore$Total length = $2l$ = 2 $\times$ 0.3 = 0.6 m

Surface tension, $S = \frac{Force\ or\ Weight}{2l}$

$$= \frac{1.5\times10^{-2}}{0.6} = 2.5\times10^{-2}\ N/m$$

Therefore, the surface tension of the film is $2.5\times10^{-2}\ N\,m^{-1}$.

---

45. During blood transfusion the needle is inserted in a vein where the gauge pressure is 2000 Pa. At what height must the blood container be placed so that blood may just enter the vein? [Use the density of whole blood from Table 10.1].

Get More Learning Materials Here : CLICK HERE www.studentbro.in

Ans. Gauge pressure, P = 2000 Pa

Density of whole blood, $\rho = 1.06 \times 10^3\ kg\ m^{-3}$

Acceleration due to gravity, g = 9.8 m/s^2

Height of the blood container = h

Pressure of the blood container, $P = h\rho g$

$$\therefore h = \frac{P}{\rho g}$$

$$= \frac{2000}{1.60 \times 10^3 \times 9.8}$$

=0.1925 m

The blood may enter the vein if the blood container is kept at a height greater than 0.1925 m, i.e., about 0.2 m.

---

46. Toricelli's barometer used mercury. Pascal duplicated it using French wine of density $984\ kg\ m^{-3}$. Determine the height of the wine column for normal atmospheric pressure.

Ans. 10.5 m

Density of mercury, $\rho_1 = 3.6 \times 10^3 kg/m^3$

Height of the mercury column, h_1 = 0.76 m

Density of French wine, $\rho_2 = 984\ kg/m^3$

Height of the French wine column = h_2

Acceleration due to gravity, g = $9.8\ m/s^2$

The pressure in both the columns is equal, i.e.,

Get More Learning Materials Here : CLICK HERE www.studentbro.in

Pressure in the mercury column = Pressure in the French wine column

$$\rho_1 h_1 g = \rho_2 h_2 g$$

$$h_2 = \frac{\rho_1 h_1}{\rho_2}$$

$$= \frac{13.6 \times 10^3 \times 0.76}{984}$$

= 10.5 m

Hence, the height of the French wine column for normal atmospheric pressure is 10.5 m.

---

47. A hydraulic automobile lift is designed to lift cars with a maximum mass of 3000 kg. The area of cross-section of the piston carrying the load is 425 cm^2. What maximum pressure would the smaller piston have to bear?

Ans. The maximum mass of a car that can be lifted, m = 3000 kg

Area of cross-section of the load-carrying piston, A = 425 cm^2 = $425 \times 10^{-4}\ m^2$

The maximum force exerted by the load, $F = mg$

= 3000 $\times$ 9.8

= 29400 N

The maximum pressure exerted on the load-carrying piston, $p = \frac{F}{A}$

$$= \frac{29400}{425 \times 10^{-4}}$$

$$= 6.917 \times 10^5\ Pa$$

Pressure is transmitted equally in all directions in a liquid. Therefore, the maximum pressure that the smaller piston would have to bear is $6.917 \times 10^5\ Pa$.

Get More Learning Materials Here : CLICK HERE www.studentbro.in

3 Marks Questions

1.Calculate the radius of new bubble formed when two bubbles of radius r_1 and r_2 coalesce?

Ans. Consider two soap bubble of radii r_1 and r_2 and volumes as v_i and v_2. Since bubble is in the form of a sphere: →

$$v_1 = \frac{4}{3}\pi r_1^3 \; ; v_2 = \frac{4}{3}\pi r_2^3$$

Ifs = surface tension of the soap solution

p_1& p_2 = excess pressure inside the two soap bubbles

$$P_1 = \frac{4S}{r_1} \; ; P_2 = \frac{4S}{r_2}$$

Let r be the radius of the new soap bubble formed when the two soap bubble coalesce under and excess of pressure inside this new soap bubble then

$$V = \frac{4}{3}\pi r^3$$

$$P = \frac{4S}{r}$$

As the new bubble is formed under isothermal condition, so Boyle's law holds good and hence

$P_1 v_1 + p_2 v_2 = pv$

Get More Learning Materials Here : CLICK HERE www.studentbro.in

$$\Rightarrow \frac{4S}{r_1} x \frac{4}{3} \pi r_1^3 + \frac{4S}{r_2} x \frac{4}{3} \pi r_2^3 = \frac{4S}{r} x \frac{4}{3} \pi r^3$$

$16\ s\pi r_1^2 + 16S\pi r_2^2 = 16S\pi r^2$

r = $\sqrt{r_1^2 + r_2^2}$

2.A liquid drop of diameter 4 mm breaks into 1000 droplets of equal size. Calculate the resultant change in the surface energy. Surface tension of the liquid is 0.07 N/m?

Ans. Since the diameter of drop = 4mm

Radius of drop = 2mm = $2x10^{-3}$m

S = Surface tension = 0.07N/m

Let r be the radius of each of the small droplets volume of big drop = 1000 x volume of the small droplets

$$\frac{4}{3} \pi r^3 = 1000 x \frac{4}{3} \pi r^3$$

or R = 10r

$$\Rightarrow r = \frac{2x10^{-3}}{10} = 2x10^{-4} m$$

original surface area of the drop = $4\pi R^2$

Total surface area of $1000x4\pi r^2 - 4\pi R^2$

= $4\pi\ [1000r^2 - R^2]$

Increase in surface = 4x $\frac{22}{2}\left(\left[1000x\left(2x10^{-4}\right)^2\right] - \left[\left(2x10^{-3}\right)^2\right]\right)$

Get More Learning Materials Here : CLICK HERE www.studentbro.in

$= 4x\frac{22}{4}\left[1000x4x10^{-8} - 4x10^{-6}\right]$

$= 8x\frac{22}{7}\left[10^{-5} - 10^{-6}\right]$

$= \frac{3168}{7}x10^{-6}m^2$

Increase in surface energy = Surface tension x Increase in surface area

$= 0.07x\frac{3168}{7}x10^{-6}$

$= 3168x10^{-8}J$

3.Two capillary tubes of length 15 cm and 5 cm and radii 0.06 cm and 0.02 cm respectively are connected in series. If the pressure difference a cross the end faces is equal to the pressure of 15 cm high water column, then find the pressure difference across the : →

1) first tube

2) Second tube.

Ans . From, Poiseuille's formula for flow of liquid through a tube of radius 'r' :→

$$V = \frac{\pi Pr^4}{8\eta l}$$

V = Volume of liquid

r = Radius of tube

$\frac{P}{l}$ = Pressure Gradient

η = Co – efficient of viscosity

Get More Learning Materials Here : CLICK HERE www.studentbro.in

When two tubes are connected in series, then the volume of liquid through both the tubes is equal.

Radius of first tube = 0.06 cm

Radius of second tube = 0.02 cm

Length of first tube = 15 cm

Length of second tube = 5 cm

Now, Volume of liquid through first tube = $V_1 = \frac{\pi P_1 r_1^4}{8\eta l_1}$

Volume of liquid through second tube, $V_2 = \frac{\pi P_2 r_2^4}{8\eta l_2}$

Equating above equations for tubes connected in Series

$$V_1 = V_2$$

$$\frac{\pi P_1 r_1^4}{8\eta l_1} = \frac{\pi P_2 r_2^4}{8\eta l_2}$$

Now, Pressure in first tube = $P_1 = (15 - h)\, sg$

S = Density of liquid

Pressure in Second tube = $P_2 = hsg$

15 cm = height of water column.

Now, $\frac{\pi(15-h)\, sg \times r_1^4}{8\eta l_1} = \frac{\pi hsg \times r_2^4}{8\,\mu l_2}$

$$\frac{(15-h) r_1^4}{1_1} = \frac{h r_2^4}{1_2}$$

Get More Learning Materials Here : CLICK HERE www.studentbro.in

$$\frac{(15-h)\times(0.06)^4}{15} = \frac{h\times(0.02)^4}{5}$$

$$\frac{(15-h)}{15}\times(6\times10^{-2})^4 = \frac{h}{5}\times(2\times10^{-2})^4$$

$$\frac{(15-h)}{15}\times1296\times\cancel{10^{-7}} = \frac{h}{5}\times16\times\cancel{10^{-7}}$$

$$\frac{(15-h)}{15}\times1296 = \frac{h}{5}$$

$$h = 14.464cm$$

∴ Pressure difference across first tube = 15-14.464

= 0.536 cm of water column

Pressure difference across second tube = 14.464 cm of water column.

4..A metallic sphere of radius 1×10^{-3} m and density 1×10^4 kg | m^3 enters a tank of water after a free fall through a high 'h' in earth's gravitational field. If its velocity remains unchanged after entering water, determine the value of h. Given :-

Co-efficient of viscosity of water = 1×10^{-3} Ns | m^2; g = 10 m | s^2; density of water = 1×10^3 kg | m^3?

Ans. The velocity acquired by the sphere in falling freely through a height h is $V=\sqrt{2gh}$

As per the conditions of the problem, this is the terminal velocity of sphere in water i.e.

Terminal Velocity of sphere in water is :- $V_T = \sqrt{2gh} \rightarrow 1)$

By Stoke's Law, the terminal velocity V_T of sphere in water is given by :-

Get More Learning Materials Here : CLICK HERE www.studentbro.in

$$VT=\frac{2\times r^2\times(P-\sigma)_g}{9\eta}$$

r = Radius of sphere = 1 X 10^{-3} m

P = Density of sphere = 1 X 10^{+4} Kg/+m^3

σ = Density of liquid = 1 X 10^3 Kg/m^3

g = Acceleration due to gravity = 10 m/s^2

η = Co-efficient of viscosity = 1 X 10^{-3} Ns/m^2

$$VT=\frac{2\times(1\times10^{-3})^2\times(1\times10^4-1\times10^3)\times10}{9\times1\times10^{-3}}$$

$$V_T=20m/s$$

From equation 1) →

$$V_T=\sqrt{2gh}$$

$$V_T^2=2gh$$

$$h=\frac{V_T^2}{2g}$$

$$h=\frac{(20)^2}{2\times10}=\frac{400}{20}=20m$$

5.What is terminal velocity and derive an expression for it?

Ans. Terminal velocity is maximum constant velocity a acquired by the body which is falling freely in a viscous medium.

When a small spherical body falls freely through viscous medium then 3 forces acts on it:-

Get More Learning Materials Here : CLICK HERE www.studentbro.in

1) Weight of body acting vertically downwards

2) Up thrust due to buoyancy = weight of liquid displaced

3) Viscous drag (F_V) acting in the direction opposite to the motion of body.

Let s = Density of material

r = Radius of spherical body

So = Density of Medium.

∴ True weight of the body = w = volume x density x g

W= $\frac{4}{3}\pi r^3 sg$

Up ward thrust F_T = Volume of Medium displaced

= $\frac{4}{3}\pi r^3 sog$

V = Terminal velocity of body

Acc. to stoke's law

F_V = $6\pi\eta rv$

When the body attains terminal velocity, thon

$F_T + F_V = W$

= $\frac{4}{3}\pi r^3 sog + 6\pi\eta rv = \frac{4}{3}\pi r^3 sg$

V = $\frac{2r^2(s-So)g}{9\eta}$

1) V directly depends on radius of body and difference of the pressure of material and

Get More Learning Materials Here : CLICK HERE www.studentbro.in

medium.

2) V inversely depends of co-efficient of viscosity

6..What is equation of continuity? Water plows through a horizontal pipe of radius, 1cm at a speed of 2m/s. What should be the diameter of nozzle if water is to come out at a speed of 10m/s?

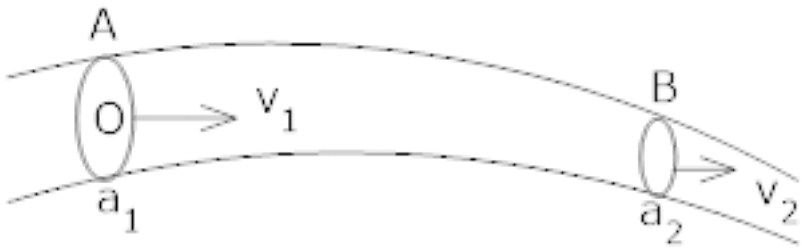

Ans. Consider a non-viscous liquid in streamline flow through a tube A B of varying cross-section

Let a_1, a_2 = area of cross – section at A and B

V_1, V_2 = Velocity of flow of liquid at A and B

S_1, S_2 = Density of liquid at A and B

Volume of liquid entering per second at A = $a_1 v_1$

Mass of liquid entering per second at A = $a_1 v_1 s_1$

Moss of liquid entering per second at B = $a_1 v_1 s_2$.

If there is no loss of liquid in tube and flow is steady, then

Mass of liquid entering per second at A = Mass of liquid leaving per second at B

$a_1 v_1 s_1 = a_2 v_2 s_2$

If the liquid is incompressible,

$s_1 = s_2 = s$

Get More Learning Materials Here : CLICK HERE www.studentbro.in

$a_1 v_1 s = a_2 v_2 s$

$a_1 v_1 = a_2 v_2$

or a v = constant

i. e V $\alpha \frac{1}{a}$

It means the larger the area of cross-section, the smaller will be the flow of liquid.

Here 1 $D_1 = 2r_1 = 2x1 = 2cm$

$D_2 = ?$

$V_1 = 2m|s$

$V_2 = 10m|s$

D_1 = Diameter

R_1 = Radius

V_1 = velocity

$a = \pi r^2$, D=2r

$= \pi \frac{d^2}{4}, \frac{D}{2} = r$

From equation of continuity

$a_1 v_1 = a_2 v_2$

$$\Rightarrow \left(\pi \frac{D_1^2}{4}\right)^2 x v_1 = \left(\pi \frac{D_2^2}{4}\right) v_2$$

Get More Learning Materials Here : CLICK HERE www.studentbro.in

$D_2 = D_1 \left(\frac{v_1}{v_2}\right)^{\frac{1}{2}}$

$= 2 \left(\frac{2}{10}\right)^{\frac{1}{2}}$

$= 2x \frac{1}{\sqrt{5}}$

$= 2x \frac{1}{2.236}$

$D_2 = 0.894cm$

7.What is Bernoulli's theorem? Show that sum of pressure, potential and kinetic energy in the streamline flow is constant?

Ans. Acc. to this theorem, for the streamline flow of an ideal liquid, the total energy that is sum of pressure energy, potential energy and kinetic energy per unit mass remains constant at every cross-section throughout the flow.

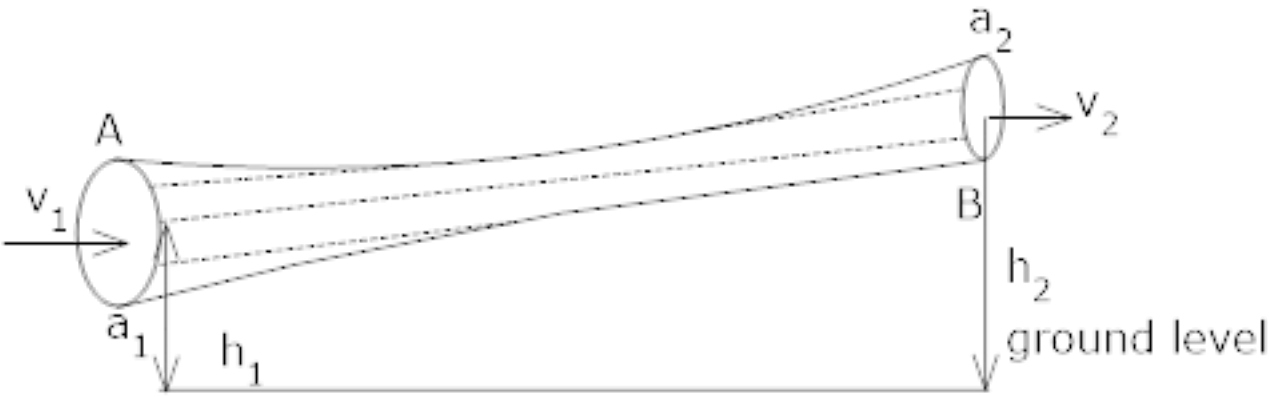

Consider a tube A B of varying cross – section.

p_1 = Pressure applied on liquid at A

p_2 = Pressure applied on liquid at B

Get More Learning Materials Here : CLICK HERE www.studentbro.in

a_1, a_2 = Area of cross – section at A & B

h_1 h_2 = height of section A and B from the ground.

v_1, v_2 = Normal velocity of liquid at A and B

s= Density of ideal liquid

Let $P_1 > P_2$

m = Mass of liquid crossing per second through any section of tube.

$a_1 v_1 s = a_2 v_2 s = m$

or $a_1 v_1 = a_2 v_2 = \frac{m}{s} = v$

As $a_1 > a_2 \therefore v_2 > v_1$

Force of on liquid at A = $p_1 a_1$

Force on liquid at B = $p_2 a_2$

Work done/second on liquid at A = $p_1 a_1$` x $v_1 = p_1 V$

Work done/second on liquid at B = p_2 V

Net work done | second by pressure energy in moving the liquid from A to B = $p_1 v - p_2 v$ →(1)

If 'm' mass of liquid flows in one second from A to B then Increases in potential energy per second from A to B = $mgh_2 - mgh_1$ →(2)

Increase in kinetic energy/second of liquid from A to B = $\frac{1}{2}mv_2^2 - \frac{1}{2}mv_1^2 \rightarrow (3)$

From, work energy principle:-

Get More Learning Materials Here : CLICK HERE www.studentbro.in

Work done by pressure energy = Increase in P. E. /sec + Increase in K. E/sec

From equation 1, 2, & 3

$P_1 v - p_2 v = (mgh_2 - mgh_1) + \frac{1}{2}mv_2^2 - \frac{1}{2}mv_1^2$

$P_1 v + mgh_1 + \frac{1}{2}mv_1^2 = p_2 v + \frac{1}{2}mv_2^2 + mgh_2$

Dividing throughout by m →

$$\frac{p_1 v}{m} + gh_1 + \frac{1}{2v}v_1^2 \pm \frac{p_2 v}{m} + \frac{1}{2}v_2^2 + gh_2$$

$$\frac{p_1}{s} + gh_1 + \frac{1}{2}v_1^2 = \frac{p_2}{s} + \frac{1}{2}v_2^2 + gh_2$$

$s1 = \frac{m}{v}$ Density

Hence, →4)

$$\frac{p}{s} + gh + \frac{1}{2}v^2 = \text{Constant}$$

$\frac{p}{s} =$ Pressure energy per unit mass

gh = potential energy per unit mass

$\frac{1}{2}v^2$ = kinetic energy per unit mass

Hence from equation), Bernoulli's theorem is proved.

8.In a horizontal pipeline of uniform area of cross – section, the pressure falls by 5 N/m^2 between two points separated by a distance of 1 Km. What is the change in kinetic energy per Kg of oil flowing at these points? Given Density of oil = 800 Kg/m^3?

Get More Learning Materials Here : CLICK HERE www.studentbro.in

Ans. Acc. to Bernoulli's theorem, total energy is conserved:→

$$\frac{P}{s}+gh+\frac{1}{2}v^2=\text{Constant}$$

For a horizontal pipe, h = 0

$$\frac{P}{s}+\frac{1}{2}v^2=\text{Constant}$$

At ends 1 and 2 :→

$$\frac{P_1}{s}+\frac{v_1^2}{2}=\frac{P_2}{s}+\frac{v_2^2}{2}$$

$$\frac{P_1-P_2}{s}=\frac{1}{2}\left(v_2^2-v_1^2\right)\rightarrow 1)$$

Change in K. E = $\frac{1}{2}m\left(v_2^2-v_1^2\right)$

Change in K. E. per Kg

$$=\frac{1}{2}\left(v_2^2-v_1^2\right)$$

$$=\frac{P_1-P_2}{s}\quad(\text{from equation 2})$$

Given, $P_1 - P_2 = 5\ N|m^2$,

$S = 800\ Kg/m^3$

Change in K. E. = $\frac{5}{800}=6.25\times10^{-3}J/Kg$

9.1) Water flows steadily along a horizontal pipe at a rate of $8 \times 10^{-3} m^3/s$. If the area of cross – section of the pipe is $40 \times 10^{-4}\ m^2$, Calculate the flow velocity of water.

Get More Learning Materials Here : CLICK HERE www.studentbro.in

2) Find the total pressure in the pipe if the static pressure in the horizontal pipe is 3 × 10^4 Pa. Density of water is 1000 Kg/m^3.

3. What is the net flow velocity if the total pressure is 3.6 × 10^4 Pa?

Ans. 1) Velocity of water = $\frac{\text{Rate of flow}}{\text{Area of Cross-Section}}$

Given, Rate of flow = 8 × 10^{-3} m^3/s

Area of cross – Section = 40 × 10^{-4} m^2

So, Velocity of water = $\frac{8\times10^{-3}}{40\times10^{-4}}$

= 2 m /s

2) Total Pressure = Static Pressure + $\frac{1}{2}sv^2$

$$=3\times10^4+\frac{1}{2}\times1000\times(2)^2 \quad (\because v=2m/s(given))$$

$$=3.2\times10^4 Pa$$

3) Total Pressure = Static Pressure + $\frac{1}{2}sv^2$

$\frac{1}{2}sv^2 =$ Total Pressure – Static Pressure

$$\frac{1}{2}\times1000\times v^2=3.6\times10^4-3\times10^4$$

$$\frac{1}{2}v^2=0.6\times10^4$$

$$v=\sqrt{\frac{2\times0.6\times10^4}{1000}}=3.5m/s$$

Get More Learning Materials Here : CLICK HERE www.studentbro.in

10. A 50 kg girl wearing high heel shoes balances on a single heel. The heel is circular with a diameter 1.0 cm. What is the pressure exerted by the heel on the horizontal floor?

Ans. Mass of the girl, m = 50 kg

Diameter of the heel, d = 1 cm = 0.01 m

Radius of the heel, $r = \frac{d}{2} = 0.005m$

Area of the heel $= \pi r^2$

$= \pi\ (0.005)^2$

$= 7.85\times10^{-5}\ m^2$

Force exerted by the heel on the floor:

$F = mg$

$= 50\times 9.8$

= 490 N

Pressure exerted by the heel on the floor:

$$p = \frac{Force}{Area}$$

$$= \frac{490}{7.85\times10^{-5}}$$

$= 6.24\times10^6\ N\ m^{-2}$

Therefore, the pressure exerted by the heel on the horizontal floor is $6.24\times10^6\ N\ m^{-2}$.

---

11. A vertical off-shore structure is built to withstand a maximum stress of 109 Pa. Is

Get More Learning Materials Here : CLICK HERE www.studentbro.in

the structure suitable for putting up on top of an oil well in the ocean? Take the depth of the ocean to be roughly 3 km, and ignore ocean currents.

Ans. Yes

The maximum allowable stress for the structure, P = 10^9 Pa

Depth of the ocean, d = 3 km = $3\times10^3\ m$

Density of water, $\rho = 10^3\ kg/m^3$

Acceleration due to gravity, g = 9.8 m/s^2

The pressure exerted because of the sea water at depth, d = ρdg

= $3\times10^3\times10^3\times9.8$

= $2.94\times10^7\ Pa$

The maximum allowable stress for the structure (109 Pa) is greater than the pressure of the sea water ($2.94\times10^7\ Pa$). The pressure exerted by the ocean is less than the pressure that the structure can withstand. Hence, the structure is suitable for putting up on top of an oil well in the ocean.

12.

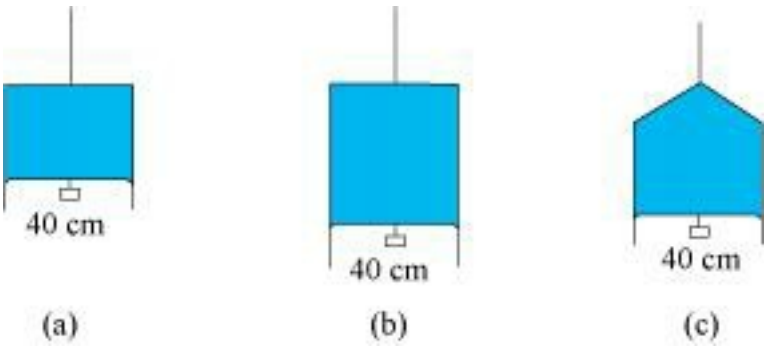

Figure 10.24 (a) shows a thin liquid film supporting a small weight = 4.5×10^{-2} N. What is the weight supported by a film of the same liquid at the same temperature in Fig. (b) and (c)? Explain your answer physically.

Ans. Take case (a):

Get More Learning Materials Here : CLICK HERE www.studentbro.in

The length of the liquid film supported by the weight, l = 40 cm = 0.4 cm

The weight supported by the film, $W = 4.5\times10^{-2}$ N

A liquid film has two free surfaces.

$\therefore$Surface tension $= \frac{W}{2l}$

$$= \frac{4.5\times10^{-2}}{2\times0.4} = 5.625\times10^{-2} N/m^{-1}$$

In all the three figures, the liquid is the same. Temperature is also the same for each case. Hence, the surface tension in figure (b) and figure (c) is the same as in figure (a), i.e., $5.625\times10^{-2} N m^{-1}$ N .

Since the length of the film in all the cases is 40 cm, the weight supported in each case is 4.5×10^{-2} N.

---

13. What is the pressure inside the drop of mercury of radius 3.00 mm at room temperature? Surface tension of mercury at that temperature (20°C) is 4.65×10^{-1} N m^{-1}. The atmospheric pressure is 1.01×10^{5} Pa. Also give the excess pressure inside the drop.

Ans. $1.01\times10^{5} Pa; 310 Pa$

Radius of the mercury drop, r = 3.00 mm = 3×10^{-3} m

Surface tension of mercury, S = 4.65×10^{-1} N m^{-1}

Atmospheric pressure, P_0 = 1.01×10^{5} Pa

Total pressure inside the mercury drop

= Excess pressure inside mercury + Atmospheric pressure

$$= \frac{2S}{r} + p_0$$

Get More Learning Materials Here : CLICK HERE www.studentbro.in

$$= \frac{2 \times 4.65 \times 10^{-1}}{3 \times 10^{-3}} + 1.01 \times 10^{5}$$

$= 1.0131 \times 10^{5}$

$= 1.01 \times 10^{5}\ Pa$

Excess pressure $= \frac{2S}{r}$

= 310 Pa

---

14. In deriving Bernoulli's equation, we equated the work done on the fluid in the tube to its change in the potential and kinetic energy. (a) What is the largest average velocity of blood flow in an artery of diameter 2×10^{-3} m if the flow must remain laminar? (b) Do the dissipative forces become more important as the fluid velocity increases? Discuss qualitatively.

Ans.(a) 1.966 m/s **(b)** Yes

(a) Diameter of the artery, d = 2×10^{-3} m

Viscosity of blood, $\eta = 2.084 \times 10^{-3}\ Pa\ s$

Density of blood, $\rho = 1.06 \times 10^{3}\ kg / m^{3}$

Reynolds' number for laminar flow, NR = 2000

The largest average velocity of blood is given as:

$$V_{avg} = \frac{N_R \eta}{\rho d}$$

$$= \frac{2000 \times 2.084 \times 10^{-3}}{1.06 \times 10^{3} \times 2 \times 10^{-3}}$$

= 1.966 m/s

Get More Learning Materials Here : CLICK HERE www.studentbro.in

Therefore, the largest average velocity of blood is 1.966 m/s.

(b) As the fluid velocity increases, the dissipative forces become more important. This is because of the rise of turbulence. Turbulent flow causes dissipative loss in a fluid.

Get More Learning Materials Here : CLICK HERE www.studentbro.in

4 Marks Questions

1. Explain why

(a) The blood pressure in humans is greater at the feet than at the brain

(b) Atmospheric pressure at a height of about 6 km decreases to nearly half of its value at the sea level, though the height of the atmosphere is more than 100 km

(c) Hydrostatic pressure is a scalar quantity even though pressure is force divided by area.

Ans:(a) The pressure of a liquid is given by the relation:

$P = h \rho g$

Where,

P = Pressure

h = Height of the liquid column

ρ = Density of the liquid

g = Acceleration due to the gravity

It can be inferred that pressure is directly proportional to height. Hence, the blood pressure in human vessels depends on the height of the blood column in the body. The height of the blood column is more at the feet than it is at the brain. Hence, the blood pressure at the feet is more than it is at the brain.

(b) Density of air is the maximum near the sea level. Density of air decreases with increase in height from the surface. At a height of about 6 km, density decreases to nearly half of its value at the sea level. Atmospheric pressure is proportional to density. Hence, at a height of 6 km from the surface, it decreases to nearly half of its value at the sea level.

(c) When force is applied on a liquid, the pressure in the liquid is transmitted in all directions. Hence, hydrostatic pressure does not have a fixed direction and it is a scalar physical quantity.

Get More Learning Materials Here : CLICK HERE www.studentbro.in

2. Fill in the blanks using the word(s) from the list appended with each statement:

(a) Surface tension of liquids generally . . . with temperatures (increases / decreases)

(b) Viscosity of gases. with temperature, whereas viscosity of liquids . . . with temperature (increases / decreases)

(c) For solids with elastic modulus of rigidity, the shearing force is proportional to ..., while for fluids it is proportional to ... (shear strain / rate of shear strain)

(d) For a fluid in a steady flow, the increase in flow speed at a constriction follows (conservation of mass / Bernoulli's principle)

(e) For the model of a plane in a wind tunnel, turbulence occurs at a ... speed for turbulence for an actual plane (greater / smaller)

Ans:(a) decreases

The surface tension of a liquid is inversely proportional to temperature.

(b) increases; decreases

Most fluids offer resistance to their motion. This is like internal mechanical friction, known as viscosity. Viscosity of gases increases with temperature, while viscosity of liquids decreases with temperature.

(c) Shear strain; Rate of shear strain

With reference to the elastic modulus of rigidity for solids, the shearing force is proportional to the shear strain. With reference to the elastic modulus of rigidity for fluids, the shearing force is proportional to the rate of shear strain.

Get More Learning Materials Here : CLICK HERE www.studentbro.in

(d) Conservation of mass/Bernoulli's principle

For a steady-flowing fluid, an increase in its flow speed at a constriction follows the conservation of mass/Bernoulli's principle.

(e) Greater

For the model of a plane in a wind tunnel, turbulence occurs at a greater speed than it does for an actual plane. This follows from Bernoulli's principle and different Reynolds' numbers are associated with the motions of the two planes.

---

3. A U-tube contains water and methylated spirit separated by mercury. The mercury columns in the two arms are in level with 10.0 cm of water in one arm and 12.5 cm of spirit in the other. What is the specific gravity of spirit?

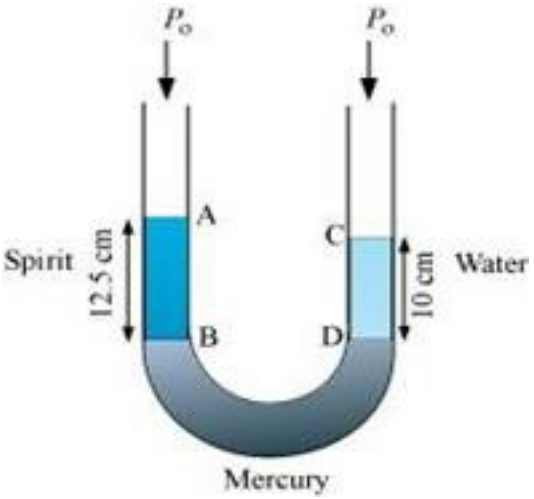

Ans. The given system of water, mercury, and methylated spirit is shown as follows:

Height of the spirit column, h_1 = 12.5 cm = 0.125 m

Height of the water column, h_2 = 10 cm = 0.1 m

P_0 = Atmospheric pressure

ρ_1 = Density of spirit

ρ_2 = Density of water

Get More Learning Materials Here : CLICK HERE www.studentbro.in

Pressure at point B = $P_0 + h_1\rho_1 g$

Pressure at point D = $P_0 + h_2\rho_2 g$

Pressure at points B and D is the same.

$$P_0 + h_1\rho_1 g = h_2\rho_2 g$$

$$\frac{\rho_1}{\rho_2} = \frac{h_2}{h_1}$$

$$= \frac{10}{12.5} = 0.8$$

Therefore, the specific gravity of spirit is 0.8.

---

4. In problem 10.9, if 15.0 cm of water and spirit each are further poured into the respective arms of the tube, what is the difference in the levels of mercury in the two arms? (Specific gravity of mercury = 13.6)

Ans. Height of the water column, h_1 = 10 + 15 = 25 cm

Height of the spirit column, h_2 = 12.5 + 15 = 27.5 cm

Density of water, $\rho_1 = 1\ g\ cm^{-3}$

Density of spirit, $\rho_2 = 0.8\ g\ cm^{-3}$

Density of mercury = $13.6\ g\ cm^{-3}$

Let *h* be the difference between the levels of mercury in the two arms.

Pressure exerted by height *h*, of the mercury column:

= $h\rho$ g

= $h \times 13.6$g ... (*i*)

Difference between the pressures exerted by water and spirit:

Get More Learning Materials Here : CLICK HERE www.studentbro.in

$= h_1\rho_1 g - h_1\rho_1 g$

$= g(25\times1 - 27.5\times0.8)$

= 3g ... (*ii*)

Equating equations (*i*) and (*ii*), we get:

13.6 *hg* = 3g

h = 0.220588 $\approx$ 0.221 cm

Hence, the difference between the levels of mercury in the two arms is 0.221 cm.

5.

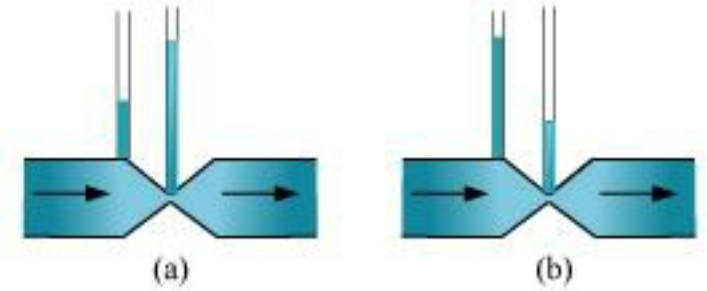

Figures 10.23 (a) and (b) refer to the steady flow of a (non-viscous) liquid. Which of the two figures is incorrect? Why?

Ans. (a)

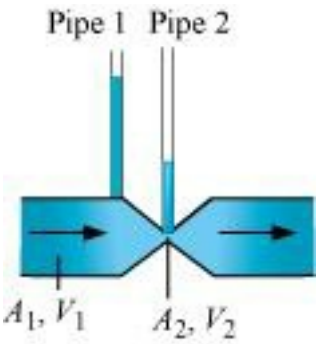

Take the case given in figure (b).

Where,

Get More Learning Materials Here : CLICK HERE www.studentbro.in

A_1 = Area of pipe1

A_2 = Area of pipe 2

V_1 = Speed of the fluid in pipe1

V_2 = Speed of the fluid in pipe 2

From the law of continuity, we have:

$$A_1V_1 = A_2V_2$$

When the area of cross-section in the middle of the venturimeter is small, the speed of the flow of liquid through this part is more. According to Bernoulli's principle, if speed is more, then pressure is less.

Pressure is directly proportional to height. Hence, the level of water in pipe 2 is less.

Therefore, figure (a) is not possible.

---

6. (a) What is the largest average velocity of blood flow in an artery of radius 2×10^{-3} m if the flow must remain laminar? (b) What is the corresponding flow rate? (Take viscosity of blood to be 2.084×10^{-3} Pa s).

Ans. (a) Radius of the artery, r = 2×10^{-3} m

Diameter of the artery, d = $2\times2\times10^{-3}$m4×10^{-3} m

Viscosity of blood, $\eta = 2.084\times10^{-3}\,Pa\,s$

Density of blood, $\rho = 1.06\times10^{3}\ kg/m^3$

Reynolds' number for laminar flow, NR = 2000

The largest average velocity of blood is given by the relation:

$$V_{avg} = \frac{N_R\eta}{\rho d}$$

Get More Learning Materials Here : CLICK HERE www.studentbro.in

$$= \frac{2000 \times 2.084 \times 10^{-3}}{1.06 \times 10^{3} \times 4 \times 10^{-3}}$$

= 0.983 m/s

Therefore, the largest average velocity of blood is 0.983 m/s.

(b) Flow rate is given by the relation:

$R = \pi r2\ V_{avg}$

$$= 3.14 \times \left(2 \times 10^{-3}\right)^{2} \times 0.983$$

$$= 1.235 \times 10^{-5}\ m^{3} s^{-1}$$

Therefore, the corresponding flow rate is $1.235 \times 10^{-5} m^{3} s^{-1}$.

---

7. Mercury has an angle of contact equal to 140° with soda lime glass. A narrow tube of radius 1.00 mm made of this glass is dipped in a trough containing mercury. By what amount does the mercury dip down in the tube relative to the liquid surface outside? Surface tension of mercury at the temperature of the experiment is 0.465 N $\mathbf{m}^{-1}$. Density of mercury = $13.6 \times 10^{3}\ \mathbf{kg\ m}^{-3}$.

Ans. Angle of contact between mercury and soda lime glass, θ = 140°

Radius of the narrow tube, r = 1 mm = 1×10^{-3} m

Surface tension of mercury at the given temperature, s = 0.465 N $\mathbf{m}^{-1}$

Density of mercury, $\rho = 13.6 \times 10^{3}\ kg / m^{3}$

Dip in the height of mercury = h

Acceleration due to gravity, g = 9.8 m / s^{2}

Surface tension is related with the angle of contact and the dip in the height as:

Get More Learning Materials Here : CLICK HERE www.studentbro.in

$$s = \frac{h\rho g r}{2\cos\theta}$$

$$\therefore h = \frac{2s\cos\theta}{r\rho g}$$

$$= \frac{2\times 0.465\times\cos 140}{1\times 10^{-3}\times 13.6\times 10^{3}\times 9.8}$$

= - 0.00534 m

= - 5.31 mm

Here, the negative sign shows the decreasing level of mercury. Hence, the mercury level dips by 5.34 mm.

---

8. The cylindrical tube of a spray pump has a cross-section of 8.0 cm^2 one end of which has 40 fine holes each of diameter 1.0 mm. If the liquid flow inside the tube is 1.5 m min^{-1}, what is the speed of ejection of the liquid through the holes?

Ans. Area of cross-section of the spray pump, $A_1 = 8cm^2 = 8\times 10^{-4}\ m^2$

Number of holes, n = 40

Diameter of each hole, d = 1 mm = $1\times 10^{-3}\ m$

Radius of each hole, $r = d/2$ = $0.5\times 10^{-3}\ m$

Area of cross-section of each hole, $a = \pi r^2 = \pi\left(0.5\times 10^{-3}\right)^2\ m^2$

Total area of 40 holes, $A_2 = n\times a$

= $40\times\pi\left(0.5\times 10^{-3}\right)^2\ m^2$

= $31.41\times 10^{-6}\ m^2$

Speed of flow of liquid inside the tube, V_1 = 1.5 m/min = 0.025 m/s

Get More Learning Materials Here : CLICK HERE www.studentbro.in

Speed of ejection of liquid through the holes = V_2

According to the law of continuity, we have:

$$A_1V_1 = A_2V_2$$

$$V_2 = \frac{A_1V_1}{A_2}$$

$$= \frac{8\times10^{-4}\times0.025}{31.61\times10^{-6}}$$

= 0.633 m/s

Therefore, the speed of ejection of the liquid through the holes is 0.633 m/s.

---

9. In Millikan's oil drop experiment, what is the terminal speed of an uncharged drop of radius 2.0×10^{-5} m and density 1.2×10^{3} kg m^{-3}? Take the viscosity of air at the temperature of the experiment to be 1.8×10^{-5} Pa s. How much is the viscous force on the drop at that speed? Neglect buoyancy of the drop due to air.

Ans. Terminal speed = 5.8 cm/s; Viscous force = $3.9\times10^{-10}\ N$

Radius of the given uncharged drop, $r = 2.0\times10^{-5}\ m$

Density of the uncharged drop, $\rho = 1.2\times10^{3}\ kg\ m^{-3}$

Viscosity of air, $\eta = 1.8\times10^{-5}\ Pa\,s$

Density of air (P_0) can be taken as zero in order to neglect buoyancy of air.

Acceleration due to gravity, g = 9.8 m/s^2

Terminal velocity (v) is given by the relation:

$$v = \frac{2r^2\times(\rho-\rho_0)g}{9\eta}$$

Get More Learning Materials Here : CLICK HERE www.studentbro.in

$$v = \frac{2\times(2.0\times10^{-5})(1.2\times10^{3}-0)9.8}{9\times1.8\times10^{-5}}$$

$$= 5.807\times10^{-2}\, m\, s^{-1}$$

$$= 5.8\, m\, s^{-1}$$

Hence, the terminal speed of the drop is 5.8 cm s^{-1}.

The viscous force on the drop is given by:

$$F = 5\pi\eta r v$$

$$\therefore F = 6\times3.14\times1.8\times10^{-5}\times2.0\times10^{-5}\times5.8\times10^{-2}$$

$$= 3.9\times10^{-10} N$$

Hence, the viscous force on the drop is $3.9\times10^{-10}\, N$.

Get More Learning Materials Here : CLICK HERE www.studentbro.in

5 Marks Questions

1.

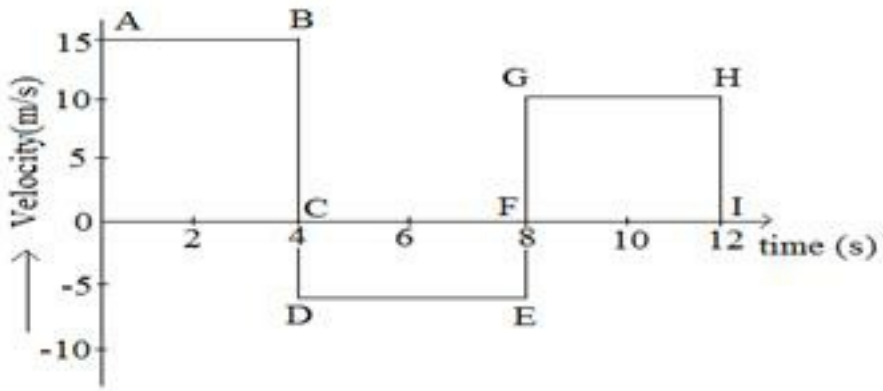

Velocity time graph of a moving particle is shown. Find the displacement (1) 0 – 4 s (2) 0 – 8 (3) 0 12 s from the graph. Also write the differences between distance and displacement.

Ans: (1) Displacement

Diving (0 – 4) s

S_1 = area of OAB s

$S_1 = 15 \times 4 = 60$ m

(2) Displacement (0 – 8s)

$S_2 = S_1$ + area (CDEF)

$S_2 = 60 + (-5) \times 4 = 60 - 20 = 40$m

(3) Displacement (0 – 12s)

$S_3 = S_1$ + area (CDEF) + area (FGHI)

$S_3 = 60 – 20 + 40 = 80$m

Distance	Displacement
1. Distance is a scalar quantity	1. Displacement is a vector quantity.
2. Distance is always positive	2. Displacement can be positive negative or zero.

Get More Learning Materials Here : CLICK HERE www.studentbro.in

2.State the principle on which Hydraulic lift work and explain its working?

Ans. Hydraulic lift works on the principle of the Pascal's law. Acc to this law, in the absence of gravity, the pressure is same at all points inside the liquid lying at the same horizontal plane

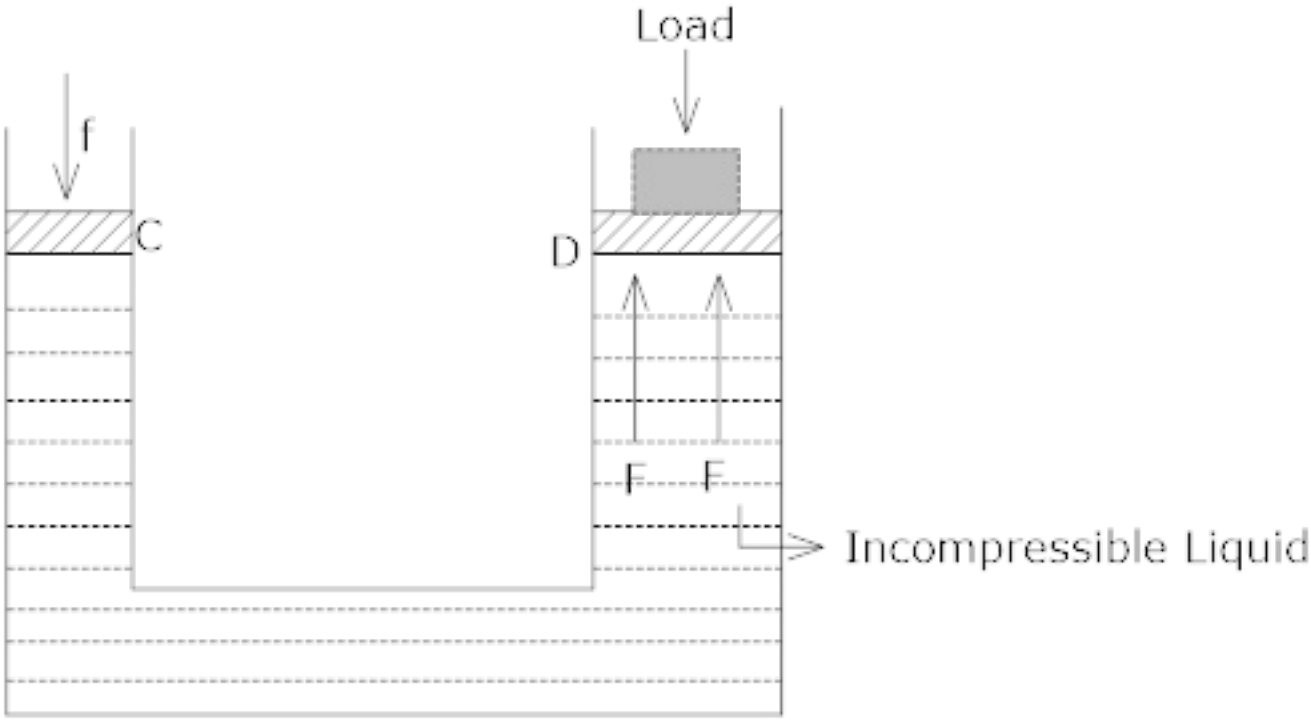

Working of Hydraulic effect:→

a = Area of cross –section of piston at C

A = Area of cross – section of piston at D.

Let a downward force f be applied on the piston C. Then the pressure exerted on the liquid, P

$$= \frac{f}{a}$$

Acc to Pascal's law, this pressure is transmitted equally to piston of cylinder D.

∴ Upward fore acting on the piston of cylinder D will be :→

Get More Learning Materials Here : CLICK HERE www.studentbro.in

F = PA

= $\frac{f}{a}A$

As A ≫ a, F ≫f

i.e. small fore applied on the smaller piston will be appearing as a very large force on the large piston. As a result of which heavy load placed on larger piston is easily lifted upwards.

3.Show that if two soap bubbles of radii a and b coalesce to from a single bubble of radius c. If the external pressure is P, show that the surface tension T of soap solution is :→ $T = \frac{P(c^3 - a^3 - b^3)}{4(a^2 + b^2 - c^2)}$

Ans . Pressure inside the bubble of radius, a = P_1 =P + $\frac{4T}{a}$

Volume of bubble of radius a, $V_1 = \frac{4}{3}\pi a^3$

Pressure inside the bubble of radius, b = $P_2 = P + \frac{4T}{b}$

Volume of the bubble of radius $b, V_2 = \frac{4}{3}\pi b^3$

Pressure inside the bubble of radius C = $P_3 = P + \frac{4T}{c}$

Volume of bubble of radius C, $V_3 = \frac{4}{3}\pi c^3$.

Since, temperature remains the same during the change, from Boyle's Law:→

Get More Learning Materials Here : CLICK HERE www.studentbro.in

$$P_1V_1 + P_2V_2 = P_3V_3$$

$$\left(P+\frac{4T}{a}\right)\times\frac{4}{3}\pi a^3 + \left(P+\frac{4T}{b}\right)\times\frac{4}{3}\pi b^3 = \left(P+\frac{4T}{c}\right)\times\frac{4}{3}\pi c^3$$

$$\frac{4}{3}P\pi a^3 + \frac{16T\pi a^2}{3} + \frac{4P\pi b^3}{3} + \frac{16T\pi b^2}{3} = \frac{4}{3}P\pi c^3 + \frac{16T\pi c^2}{3}$$

$$\frac{4}{3}P\pi a^3 + \frac{16T\pi a^2}{3} + \frac{4P\pi b^3}{3} + \frac{16T\pi b^2}{3} - \frac{4}{3}P\pi c^3 - \frac{16T\pi c^2}{3} = 0$$

Taking $\frac{4\pi}{3}$ common from above equation

$$Pa^3 + 4Ta^2 + 4b^3 + 4Tb^2 - Pc^3 - 4Tc^2 = 0$$

$$P\left(a^3+b^3-c^3\right) + 4T\left(a^2+b^2-c^2\right) = 0$$

$$-P\left(a^3+b^3-c^3\right) = 4T\left(a^2-b^2-c^2\right)$$

or

$$4\mathrm{T}\left(a^2+b^2-c^2\right) = P\left(c^3-a^3-b^3\right)$$

$$T = \frac{P\left(c^3-a^3-b^3\right)}{4\left(a^2+b^2-c^2\right)}$$

---

4. Explain why

(a) The angle of contact of mercury with glass is obtuse, while that of water with glass is acute.

Get More Learning Materials Here : CLICK HERE www.studentbro.in

(b) Water on a clean glass surface tends to spread out while mercury on the same surface tends to form drops. (Put differently, water wets glass while mercury does not.)

(c) Surface tension of a liquid is independent of the area of the surface

(d) Water with detergent dissolved in it should have small angles of contact.

(e) A drop of liquid under no external forces is always spherical in shape

Ans.(a) The angle between the tangent to the liquid surface at the point of contact and the surface inside the liquid is called the angle of contact (θ), as shown in the given figure.

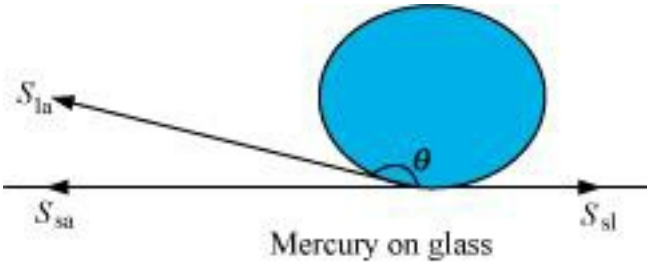

Mercury on glass

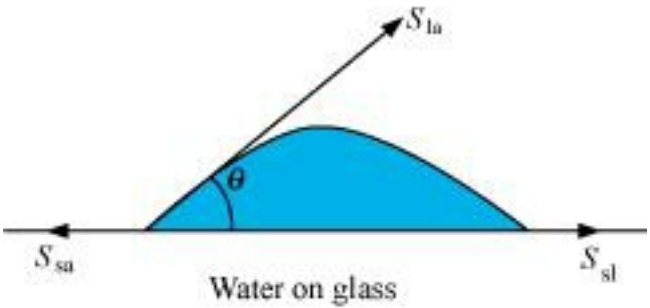

Water on glass

$$= \frac{2s\cos\theta}{r_1\rho g} - \frac{2s\cos\theta}{r_2\rho g}$$

$S_{la}, S_{sa},$ and S_{sl} are the respective interfacial tensions between the liquid-air, solid-air, and solid-liquid interfaces. At the line of contact, the surface forces between the

three media must be in equilibrium, i.e.,

$$\cos\theta = \frac{S_{sa} - S_{sl}}{S_{la}}$$

The angle of contact θ , is obtuse if $S_{sa} < S_{la}$ (as in the case of mercury on glass). This angle

Get More Learning Materials Here : CLICK HERE www.studentbro.in

is acute if $S_{sl} < S_{la}$ (as in the case of water on glass).

(b) Mercury molecules (which make an obtuse angle with glass) have a strong force of attraction between themselves and a weak force of attraction toward solids. Hence, they tend to form drops.

On the other hand, water molecules make acute angles with glass. They have a weak force of attraction between themselves and a strong force of attraction toward solids. Hence, they tend to spread out.

(c) Surface tension is the force acting per unit length at the interface between the plane of a liquid and any other surface. This force is independent of the area of the liquid surface. Hence, surface tension is also independent of the area of the liquid surface.

(d) Water with detergent dissolved in it has small angles of contact (θ). This is because for a small θ, there is a fast capillary rise of the detergent in the cloth. The capillary rise of a liquid is directly proportional to the cosine of the angle of contact (θ). If θ is small, then $\cos\theta$ will be large and the rise of the detergent water in the cloth will be fast.

(e) A liquid tends to acquire the minimum surface area because of the presence of surface tension. The surface area of a sphere is the minimum for a given volume. Hence, under no external forces, liquid drops always take spherical shape.

---

5. Explain why

(a) To keep a piece of paper horizontal, you should blow over, not under, it

(b) When we try to close a water tap with our fingers, fast jets of water gush through the openings between our fingers

(c) The size of the needle of a syringe controls flow rate better than the thumb pressure exerted by a doctor while administering an injection

(d) A fluid flowing out of a small hole in a vessel results in a backward thrust on the vessel

(e) A spinning cricket ball in air does not follow a parabolic trajectory

Get More Learning Materials Here : CLICK HERE www.studentbro.in

Ans.(a) When air is blown under a paper, the velocity of air is greater under the paper than it is above it. As per Bernoulli's principle, atmospheric pressure reduces under the paper. This makes the paper fall. To keep a piece of paper horizontal, one should blow over it. This increases the velocity of air above the paper. As per Bernoulli's principle, atmospheric pressure reduces above the paper and the paper remains horizontal.

(b) According to the equation of continuity:

$Area \times Velocity$ = Constant

For a smaller opening, the velocity of flow of a fluid is greater than it is when the opening is bigger. When we try to close a tap of water with our fingers, fast jets of water gush through the openings between our fingers. This is because very small openings are left for the water to flow out of the pipe. Hence, area and velocity are inversely proportional to each other.

(c) The small opening of a syringe needle controls the velocity of the blood flowing out. This is because of the equation of continuity. At the constriction point of the syringe system, the flow rate suddenly increases to a high value for a constant thumb pressure applied.

(d) When a fluid flows out from a small hole in a vessel, the vessel receives a backward thrust. A fluid flowing out from a small hole has a large velocity according to the equation of continuity:

$Area \times Velocity$ = Constant

According to the law of conservation of momentum, the vessel attains a backward velocity because there are no external forces acting on the system.

(e)A spinning cricket ball has two simultaneous motions - rotatory and linear. These two types of motion oppose the effect of each other. This decreases the velocity of air flowing below the ball. Hence, the pressure on the upper side of the ball becomes lesser than that on the lower side. An upward force acts upon the ball. Therefore, the ball takes a curved path. It does not follow a parabolic path.

6. Glycerine flows steadily through a horizontal tube of length 1.5 m and radius 1.0 cm. If the amount of glycerine collected per second at one end is 4.0×10^{-3} kg s^{-1}, what is

Get More Learning Materials Here : CLICK HERE www.studentbro.in

the pressure difference between the two ends of the tube? (Density of glycerine = $1.3\times10^{3}\ \mathrm{kg\ m^{-3}}$ and viscosity of glycerine = 0.83 Pa s)

Ans. $9.8\times10^{2}\,Pa$

Length of the horizontal tube, l = 1.5 m

Radius of the tube, r = 1 cm = 0.01 m

Diameter of the tube, $d = 2r$ = 0.02 m

Glycerine is flowing at a rate of $4.0\times10^{-3}\,kg\ s^{-1}$.

$M = 4.0\times10^{-3}\,kg\ s^{-1}$

Density of glycerine, $\rho = 1.3\times10^{3}\,kg\ m^{-3}$

Viscosity of glycerine, η = 0.83 Pa s

Volume of glycerine flowing per sec:

$$V = \frac{M}{\rho}$$

$$= \frac{4.0\times10^{-3}}{1.3\times10^{3}}$$

$$= 3.08\times10^{-6}\ m^{3}\ s^{-1}$$

According to Poiseville's formula, we have the relation for the rate of flow:

$$V = \frac{\pi p r^{4}}{8\eta l}$$

Where, p is the pressure difference between the two ends of the tube

$$\therefore p = \frac{V 8\eta l}{\pi r^{4}}$$

Get More Learning Materials Here : CLICK HERE www.studentbro.in

$$= \frac{3.09\times10^{-5}\times8\times0.83\times1.5}{\pi\times(0.01)^4}$$

$$= 9.8\times10^2\ Pa$$

Reynolds' number is given by the relation:

$$R = \frac{4\rho V}{\pi d\eta}$$

$$= \frac{4\times1.3\times10^3\times3.08\times10^{-5}}{\pi\times(0.02)\times0.83} = 0.3$$

Reynolds' number is about 0.3. Hence, the flow is laminar.

---

7. In a test experiment on a model aeroplane in a wind tunnel, the flow speeds on the upper and lower surfaces of the wing are 70 m s^{-1} and 63 m s^{-1} respectively. What is the lift on the wing if its area is 2.5 m^2 ? Take the density of air to be 1.3 kg m^{-3}.

Ans. Speed of wind on the upper surface of the wing, V_1 = 70 m/s

Speed of wind on the lower surface of the wing, V_2 = 63 m/s

Area of the wing, A = 2.5 m^2

Density of air, ρ = 1.3 kg m^{-3}

According to Bernoulli's theorem, we have the relation:

$$P_1 + \frac{1}{2}\rho V_1^2 = P_2 + \frac{1}{2}\rho V_2^2$$

$$P_1 - P_2 = \frac{1}{2}\rho\left(V_1^2 - V_2^2\right)$$

Where,

Get More Learning Materials Here : CLICK HERE www.studentbro.in

P_1 = Pressure on the upper surface of the wing

P_2 = Pressure on the lower surface of the wing

The pressure difference between the upper and lower surfaces of the wing provides lift to the aeroplane.

Lift on the wing $=(P_2-P_1)A$

$$=\frac{1}{2}\rho\left(V_1^2-V_2^2\right)A$$

$$=\frac{1}{2}1.3\left((70)^2-(63)^2\right)\times 2.5$$

= 1512.87

= $1.51\times 10^3\ N$

Therefore, the lift on the wing of the aeroplane is $1.51\times 10^3\ N$.

---

8. What is the excess pressure inside a bubble of soap solution of radius 5.00 mm, given that the surface tension of soap solution at the temperature (20 °C) is $2.50\times 10^{-2}\ \mathrm{N\ m^{-1}}$? If an air bubble of the same dimension were formed at depth of 40.0 cm inside a container containing the soap solution (of relative density 1.20), what would be the pressure inside the bubble? (1 atmospheric pressure is $1.01\times 10^5\ \mathrm{Pa}$).

Ans. Excess pressure inside the soap bubble is 20 Pa;

Pressure inside the air bubble is $1.06\times 10^5\ \mathrm{Pa}$

Soap bubble is of radius, r = 5.00 mm = $5\times 10^{-3}\ m$

Surface tension of the soap solution, S = $2.50\times 10^{-2}\ \mathrm{N\ m^{-1}}$

Relative density of the soap solution = 1.20

∴Density of the soap solution, $\rho = 1.2\times 10^3\ kg/m^3$

Get More Learning Materials Here : CLICK HERE www.studentbro.in

Air bubble formed at a depth, h = 40 cm = 0.4 m

Radius of the air bubble, r = 5 mm = $5\times10^{-3}\ m$

1 atmospheric pressure = $\mathbf{1.01\times10^{5}\ Pa}$

Acceleration due to gravity, g = 9.8 m/s^2

Hence, the excess pressure inside the soap bubble is given by the relation:

$$p=\frac{4S}{r}$$

$$=\frac{4\times2.5\times10^{-2}}{5\times10^{-3}}$$

= 20 Pa

Therefore, the excess pressure inside the soap bubble is 20 Pa.

The excess pressure inside the air bubble is given by the relation:

$$p'=\frac{4S}{r}$$

$$=\frac{2\times2.5\times10^{-2}}{5\times10^{-3}}$$

= 10 Pa

Therefore, the excess pressure inside the air bubble is 10 Pa.

At a depth of 0.4 m, the total pressure inside the air bubble

= Atmospheric pressure + $h\rho$ g + P'

$$=1.01\times10^{5}+0.4\times1.2\times10^{3}\times9.8+10$$

$$=1.057\times10^{5}\ Pa$$

Get More Learning Materials Here : CLICK HERE www.studentbro.in

1.06×10^5 Pa

Therefore, the pressure inside the air bubble is 1.06×10^5 Pa

---

9. A tank with a square base of area 1.0 m^2 is divided by a vertical partition in the middle. The bottom of the partition has a small-hinged door of area 20 cm^2. The tank is filled with water in one compartment, and an acid (of relative density 1.7) in the other, both to a height of 4.0 m. compute the force necessary to keep the door close.

Ans. Base area of the given tank, A = 1.0 m^2

Area of the hinged door, a = 20 $cm^2 = 20 \times 10^{-4}\ m^2$

Density of water, $\rho_1 = 10^3\ kg/m^3$

Density of acid, $\rho_2 = 1.7 \times 10^3\ kg/m^3$

Height of the water column, h_1 = 4 m

Height of the acid column, h_2 = 4 m

Acceleration due to gravity, g = 9.8

Pressure due to water is given as:

$$p_1 = h_1 \rho_1 g$$

$$= 4 \times 10^3 \times 9.8$$

$$= 3.92 \times 10^4\ Pa$$

Pressure due to acid is given as:

$$p_2 = h_2 \rho_2 g$$

$$= 4 \times 1.7 \times 10^3 \times 9.8$$

$$= 6.664 \times 10^4\ Pa$$

Get More Learning Materials Here : CLICK HERE www.studentbro.in

Pressure difference between the water and acid columns:

$$\Delta p = p_2 - p_1$$

$$= 6.664 \times 10^4 - 3.92 \times 10^4$$

$$= 2.744 \times 10^4 \ Pa$$

Hence, the force exerted on the door = $\Delta P \times a$

$$= 2.744 \times 10^4 \times 20 \times 10^{-4}$$

= 54.88 N

Therefore, the force necessary to keep the door closed is 54.88 N.

10.

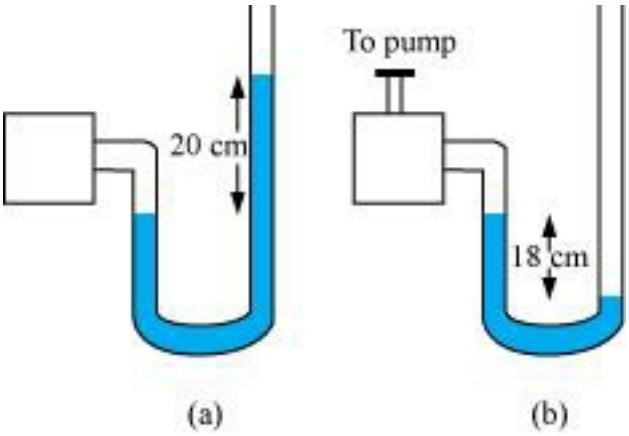

A manometer reads the pressure of a gas in an enclosure as shown in Fig. 10.25 (a) When a pump removes some of the gas, the manometer reads as in Fig. 10.25 (b) The liquid used in the manometers is mercury and the atmospheric pressure is 76 cm of mercury.

(a) Give the absolute and gauge pressure of the gas in the enclosure for cases (a) and (b), in units of cm of mercury.

(b) How would the levels change in case (b) if 13.6 cm of water (immiscible with mercury) are poured into the right limb of the manometer? (Ignore the small change in the volume of the gas).

Ans.(a) 96 cm of Hg & 20 cm of Hg; 58 cm of Hg & –18 cm of Hg

Get More Learning Materials Here : CLICK HERE www.studentbro.in

(b) 19 cm

(a) *For figure* (a)

Atmospheric pressure, P_0 = 76 cm of Hg

Difference between the levels of mercury in the two limbs gives gauge pressure

Hence, gauge pressure is 20 cm of Hg.

Absolute pressure = Atmospheric pressure + Gauge pressure

= 76 + 20 = 96 cm of Hg

For figure (b)

Difference between the levels of mercury in the two limbs = –18 cm

Hence, gauge pressure is–18 cm of Hg.

Absolute pressure = Atmospheric pressure + Gauge pressure

= 76 cm – 18 cm = 58 cm

(b) 13.6 cm of water is poured into the right limb of figure (b).

Relative density of mercury = 13.6

Hence, a column of 13.6 cm of water is equivalent to 1 cm of mercury.

Let *h* be the difference between the levels of mercury in the two limbs.

The pressure in the right limb is given as:

P_R = Atmospheric pressure + 1 cm of Hg

= 76 + 1 = 77 cm of Hg ... (*i*)

The mercury column will rise in the left limb.

Hence, pressure in the left limb, $P_L = 58 + h$ .....(ii)

Get More Learning Materials Here : CLICK HERE www.studentbro.in

Equating equations (*i*) and (*ii*), we get:

77 = 58 + h

$\therefore h$ = 19 cm

Hence, the difference between the levels of mercury in the two limbs will be 19 cm.

---

11. A plane is in level flight at constant speed and each of its two wings has an area of 25 m^2. If the speed of the air is 180 km/h over the lower wing and 234 km/h over the upper wing surface, determine the plane's mass. (Take air density to be 1 kg m^2).

Ans. The area of the wings of the plane, $A = 2 \times 25 = 50$ m^2

Speed of air over the lower wing, V_1 = 180 km/h = 50 m/s

Speed of air over the upper wing, V_2 = 234 km/h = 65 m/s

Density of air, $\rho = 1\ kg\ m^{-3}$

Pressure of air over the lower wing = P_1

Pressure of air over the upper wing= P_2

The upward force on the plane can be obtained using Bernoulli's equation as:

$$P_1 + \frac{1}{2}\rho V_1^2 = P_2 + \frac{1}{2}\rho V_2^2$$

$$P_1 - P_2 = \frac{1}{2}\rho\left(V_2^2 - V_1^2\right) \text{.....(i)}$$

The upward force (*F*) on the plane can be calculated as:

$$(P_1 - P_2)A$$

$$= \frac{1}{2}\rho\left(V_2^2 - V_1^2\right)A \text{ Using equation (i)}$$

Get More Learning Materials Here : CLICK HERE www.studentbro.in

$$= \frac{1}{2} \times 1 \times \left((62)^2 - (50)^2 \right) 50$$

= 43125N

Using Newton's force equation, we can obtain the mass (*m*) of the plane as:

F = mg

$$\therefore m = \frac{43125}{9.8}$$

= 4400.51 kg

~ 4400 kg

Hence, the mass of the plane is about 4400 kg.

---

12. Two narrow bores of diameters 3.0 mm and 6.0 mm are joined together to form a U-tube open at both ends. If the U-tube contains water, what is the difference in its levels in the two limbs of the tube? Surface tension of water at the temperature of the experiment is 7.3×10^{-2} N m^{-1}. Take the angle of contact to be zero and density of water to be 1.0×10^{3} kg m^{-3} (g = 9.8 m s^{-2}).

Ans. Diameter of the first bore, d_1 = 3.0 mm = 3×10^{-3} m

Hence, the radius of the first bore, $r_1 = \frac{d_1}{2} = 1.5 \times 10^{-3}\ m$

Diameter of the second bore, d_2 = 6.0 mm

Hence, the radius of the second bore, $r_2 = \frac{d_2}{2} = 1.5 \times 10^{-3}\ m$

Surface tension of water, *s* = 7.3×10^{-2} N m^{-1}

Angle of contact between the bore surface and water, θ= 0

Get More Learning Materials Here : CLICK HERE www.studentbro.in

Density of water, $\rho = 1.0 \times 10^3 \ kg / m^{-3}$

Acceleration due to gravity, g = 9.8 m / s^2

Let h_1 and h_2 be the heights to which water rises in the first and second tubes respectively. These heights are given by the relations:

$$h_1 = \frac{2s\cos\theta}{r_1 \rho g} \text{ ....(i)}$$

$$h_2 = \frac{2s\cos\theta}{r_2 \rho g} \text{ .....(ii)}$$

The difference between the levels of water in the two limbs of the tube can be calculated as:

$$= \frac{2s\cos\theta}{r_1 \rho g} - \frac{2s\cos\theta}{r_2 \rho g}$$

$$= \frac{2s\cos\theta}{\rho g}\left[\frac{1}{r_1} - \frac{1}{r_2}\right]$$

$$= \frac{2 \times 7.3 \times 10^{-2} \times 1}{1 \times 10^3 \times 9.8}\left[\frac{1}{1.5 \times 10^{-3}} - \frac{1}{3 \times 10^{-3}}\right]$$

$$4.966 \times 10^{-3} m$$

= 4.97 mm

Hence, the difference between levels of water in the two bores is 4.97 mm.

---

13. (a) It is known that density ρ of air decreases with height *y* as e^{-y/y_0}

Where $p_0 = 1.25 kgm^{-3}$ is the density at sea level, and y_0 is a constant. This density variation is called the law of atmospheres. Obtain this law assuming that the temperature of atmosphere remains a constant (isothermal conditions). Also assume that the value of gremains constant.

Get More Learning Materials Here : CLICK HERE www.studentbro.in

(b) A large He balloon of volume 1425 m^3 is used to lift a payload of 400 kg. Assume that the balloon maintains constant radius as it rises. How high does it rise?

[Take y_0 = 8000 m and ρ_{He} = 0.18 kg m^{-3}].

Ans.(a) Volume of the balloon, V = 1425 m^{-3}

Mass of the payload, m = 400 kg

Acceleration due to gravity, g = 9.8 m/s^2

$$y_0 = 8000m$$

$$\rho_{He} = 0.18 kg\ m^{-3}$$

$$\rho_0 = 1.25\ kg/m^3$$

Density of the balloon = ρ

Height to which the balloon rises = y

Density (ρ) of air decreases with height (y) as:

$$\rho = \rho o^{e^{-y/yo}}$$

$$\frac{\rho}{\rho_o} = e^{-y/yo} \ldots (i)$$

This density variation is called the law of atmospherics.

It can be inferred from equation (i) that the rate of decrease of density with height is directly proportional to , i.e.,

$$-\frac{d\rho}{dy} \propto \rho$$

$$\frac{d\rho}{dy} = -k\rho$$

Get More Learning Materials Here : CLICK HERE www.studentbro.in

$$\frac{d\rho}{\rho} = -kdy$$

Where, k is the constant of proportionality

Height changes from 0 to y, while density changes from ρ_o to ρ .

Integrating the sides between these limits, we get:

$$\int_{\rho_o}^{\rho} \frac{d\rho}{\rho} = \int_{o}^{y} kdy$$

$$\left[\log_e \rho\right]_{\rho_o}^{\rho} = -ky$$

$$\log_e \frac{\rho}{\rho_0} = -ky$$

$$\frac{\rho}{\rho_0} = e^{-ky} \text{ .....(ii)}$$

Comparing equation (i) and (ii), we get:

$$y_o = \frac{1}{k}$$

$$k = \frac{1}{y_o} \text{ .....(iii)}$$

From equation (i) and (ii), we get:

$$\rho = \rho o^{e^{-y/y_o}}$$

Density $\rho = \frac{Mass}{Volume}$

$$= \frac{Mass\ of\ the\ payload + Mass\ of\ helium}{Volume}$$

Get More Learning Materials Here : CLICK HERE www.studentbro.in

$$= \frac{m + V\rho_{he}}{V}$$

$$= \frac{400 + 1425 \times 0.18}{1425}$$

$$= 0.46\, kg / m^3$$

From equation (ii) and (iii), we can obtain y as:

(b)$\rho = \rho o^{e^{-y/yo}}$

Log = $\frac{\rho}{\rho_0} = -\frac{y}{y_o}$

$$\therefore y = -8000 \times \log_e \frac{0.46}{1.25}$$

$$= -8000 \times -1$$

= 8000m = 8km

Hence, the balloon will rise to a height of 8 km.

Get More Learning Materials Here : CLICK HERE www.studentbro.in